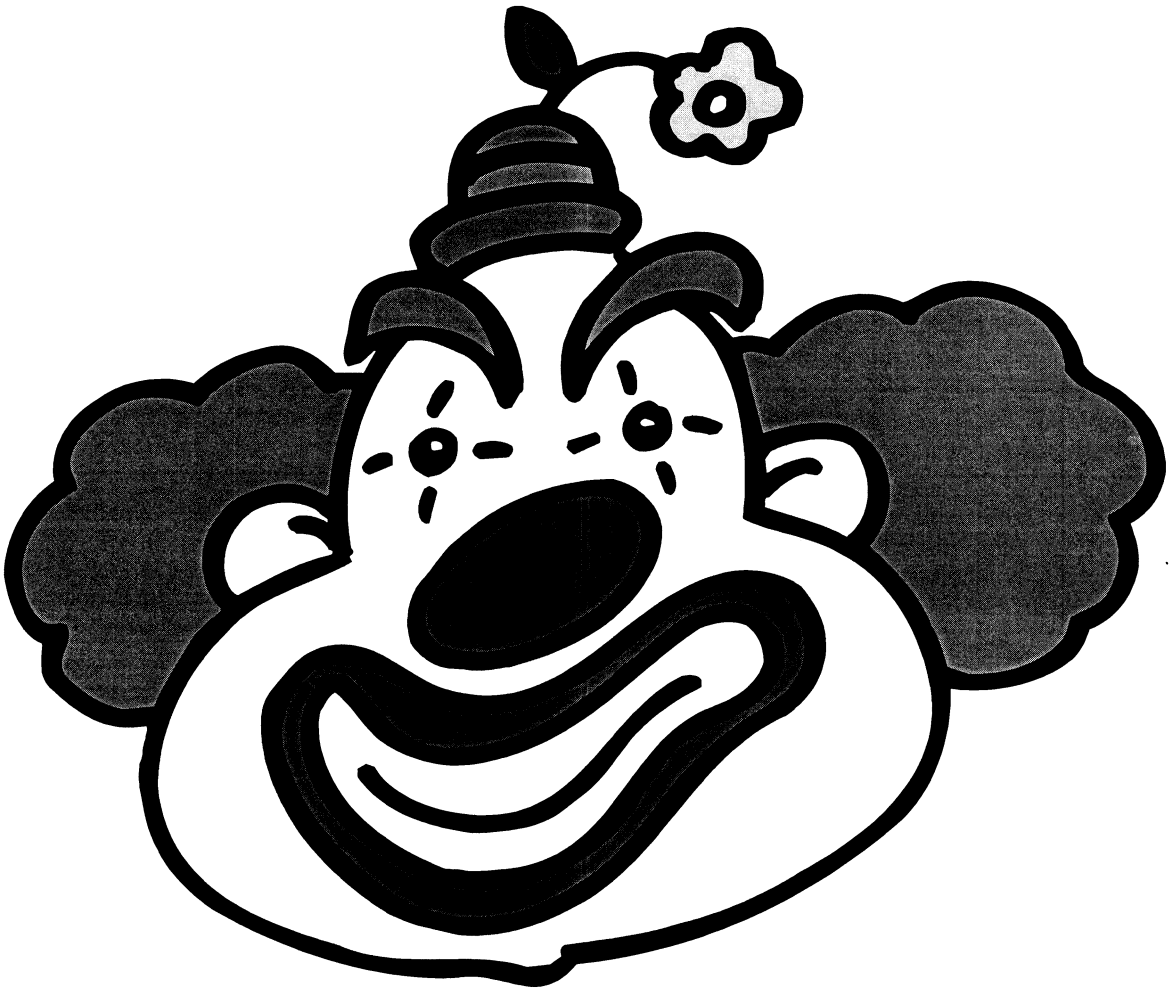

ข้อสอบ ครั้งที่ 3 ชุดที่ 2

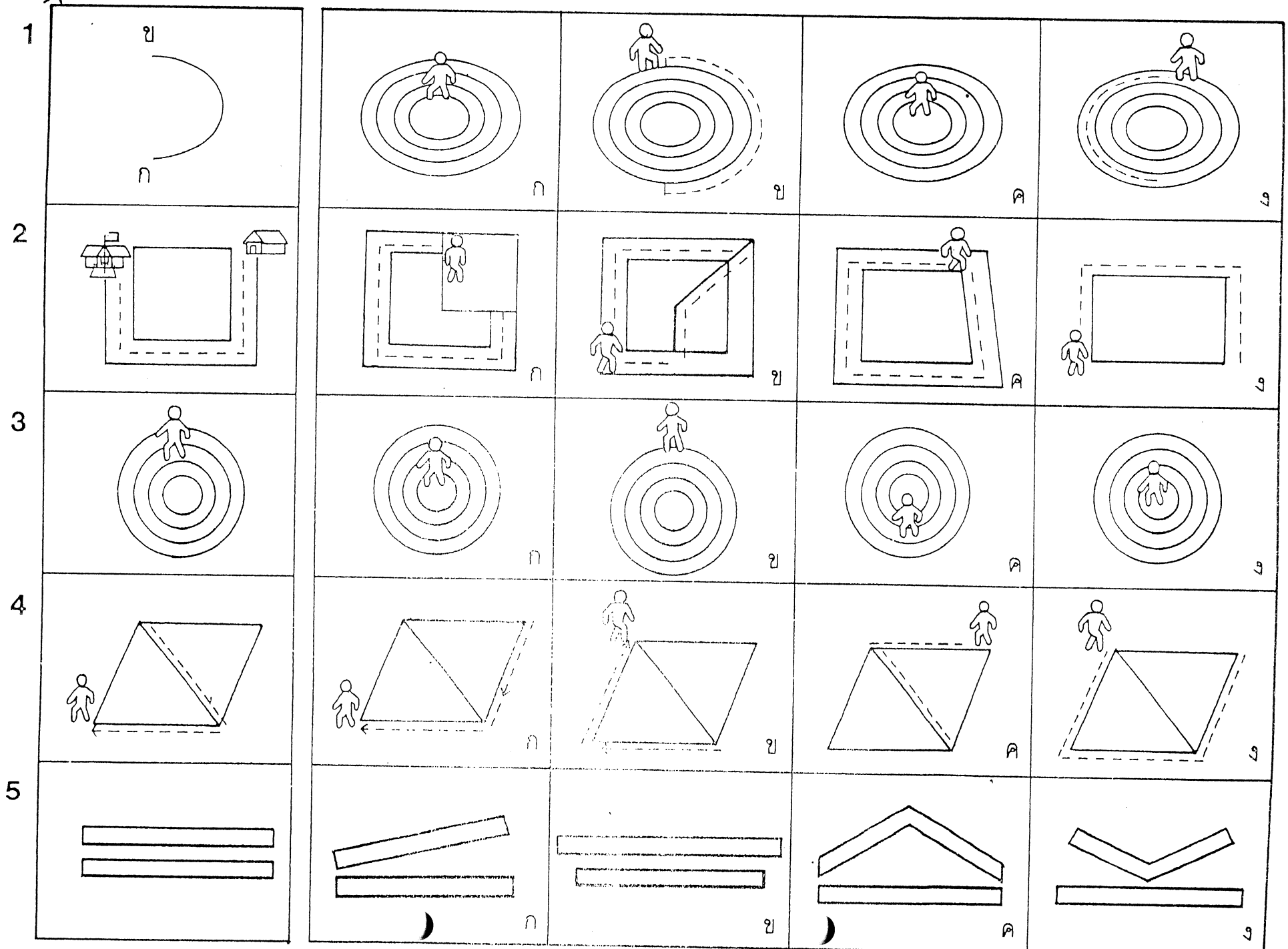

X ภาพที่มีระยะทาง หรือความยาวเท่ากับภาพแรก

1

หาความสัมพันธ์ของปริมาณน้ำที่กำหนดในภาพแรก โดย X

6	ภาพใดแสดงการรินน้ำจากเหยือกลงแก้วอย่างถูกวิธี 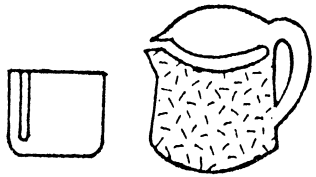	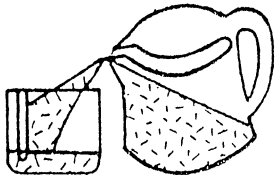 ก	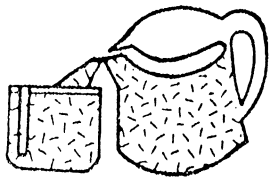 ข	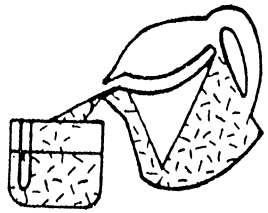 ค	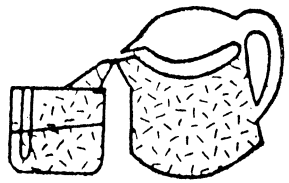 ง
7	น้ำในแก้ว ข้อใดเท่ากับภาพแรก 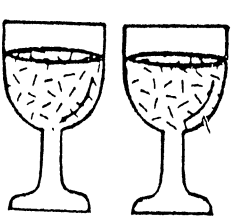	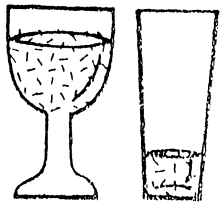 ก	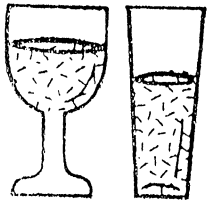 ข	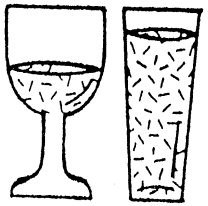 ค	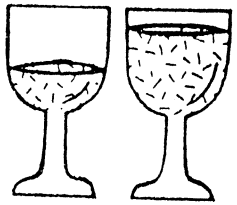 ง
8	น้ำในแก้ว ข้อใดมีปริมาณเท่ากับภาพแรก 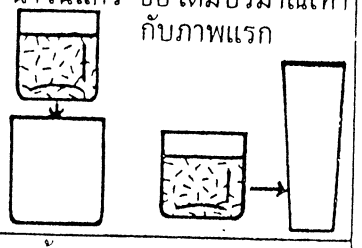	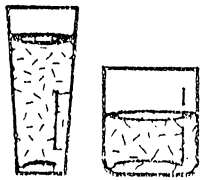 ก	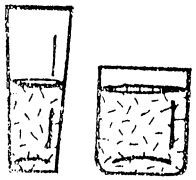 ข	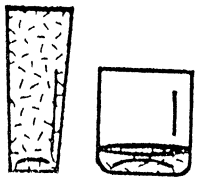 ค	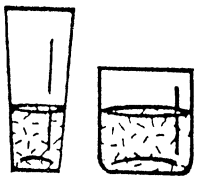 ง
9	เทน้ำลงภาชนะใด ไม่ล้น 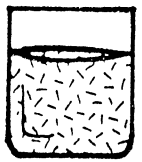	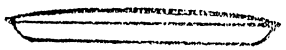 ก	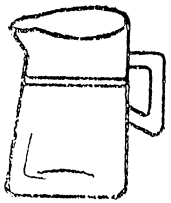 ข	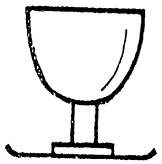 ค	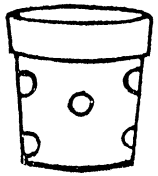 ง
10	น้ำข้อใด เท่ากับภาพแรก 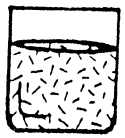	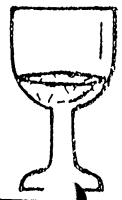 ก	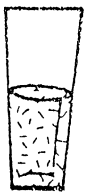 ข	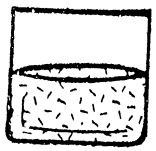 ค	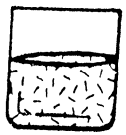 ง

จงลำดับเหตุการณ์ โดยใส่ตัวเลขใน □

11

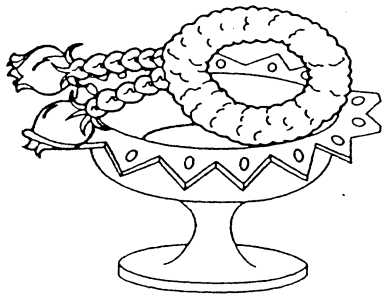

ก

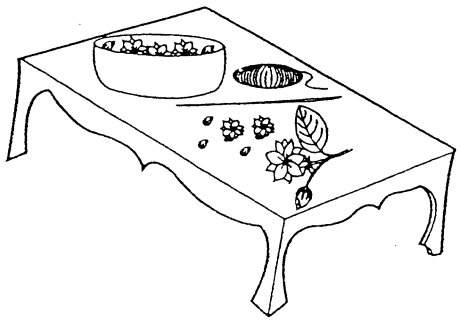

ข

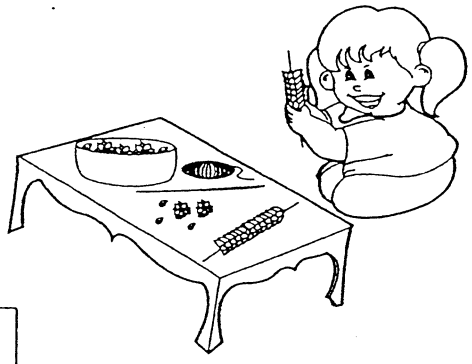

ค

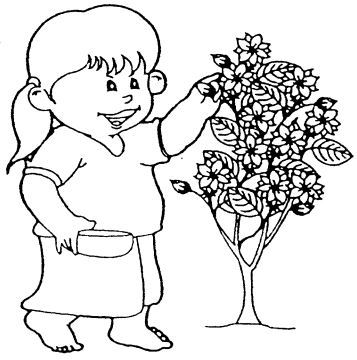

ง

12

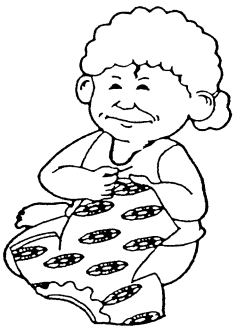

ก

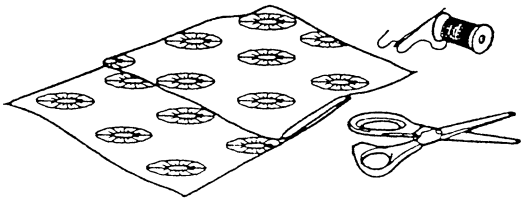

ข

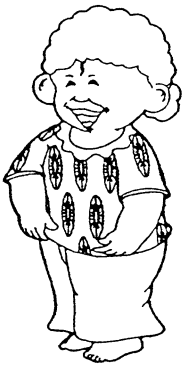

ค

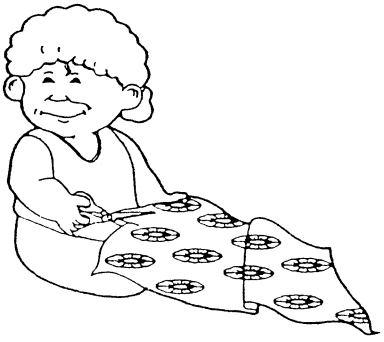

ง

13

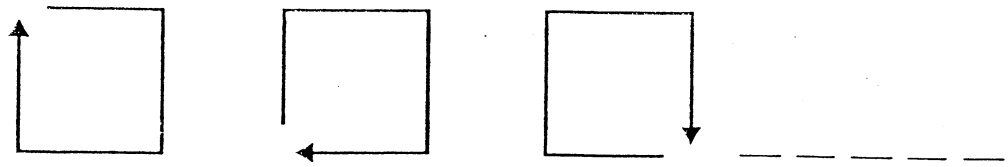

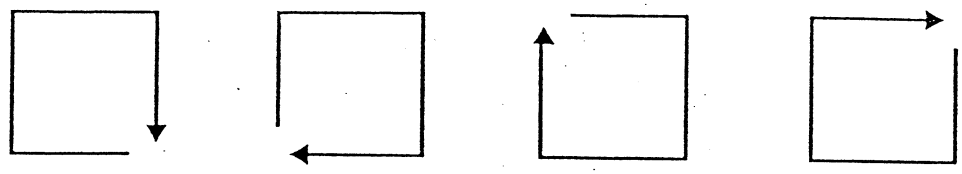

1 2 3 4

14

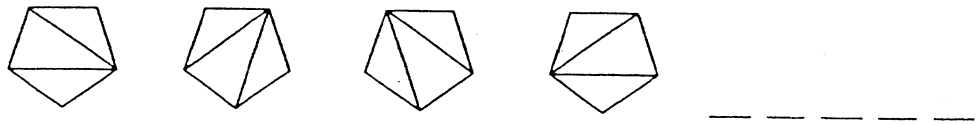

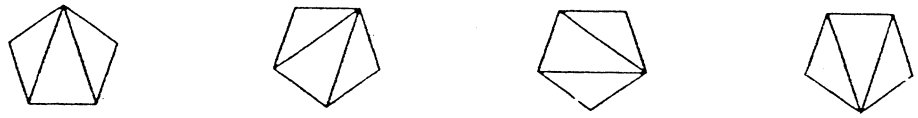

1 2 3 4

15

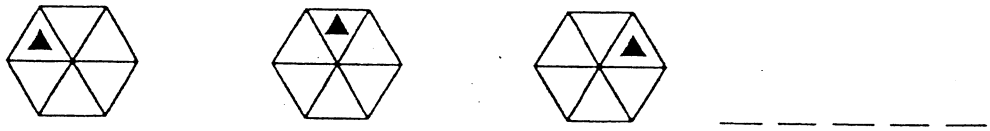

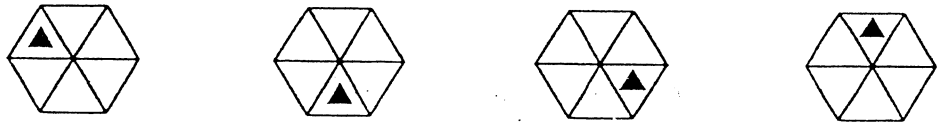

1 2 3 4

16.

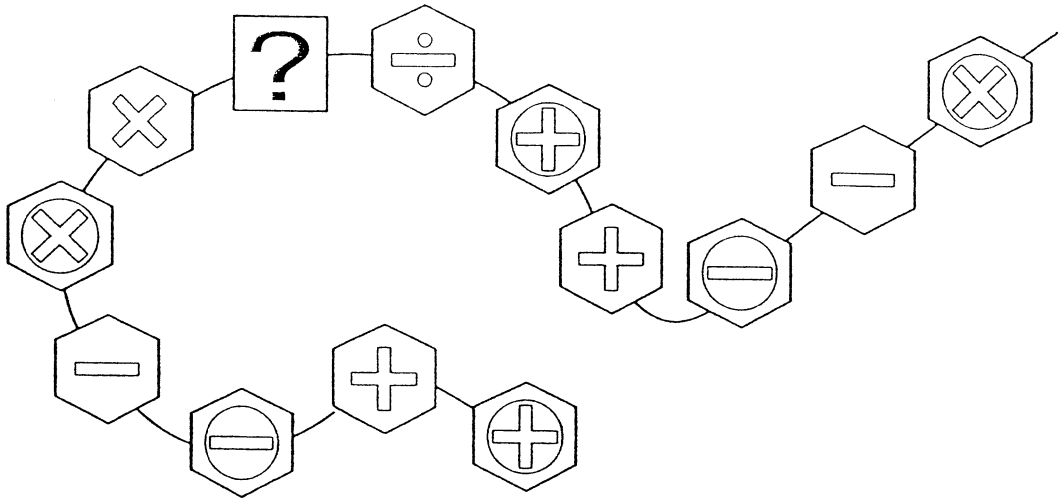

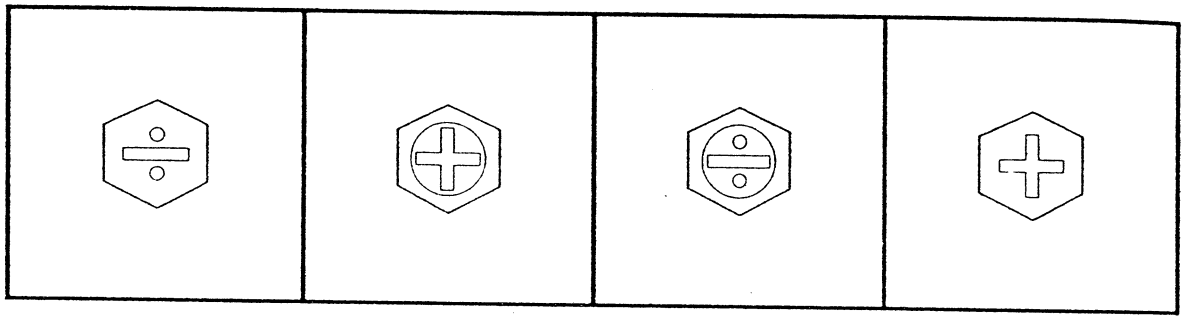

ก ข ค ง

17.

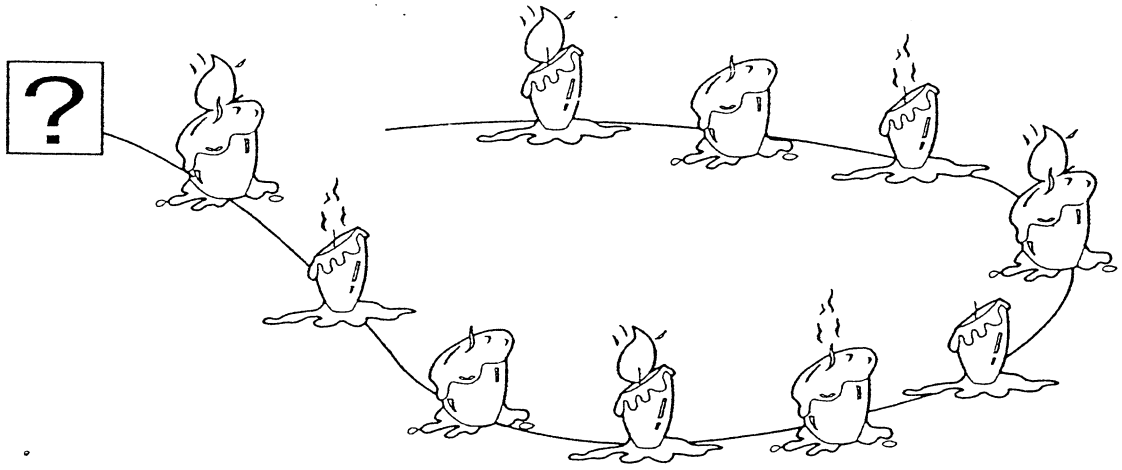

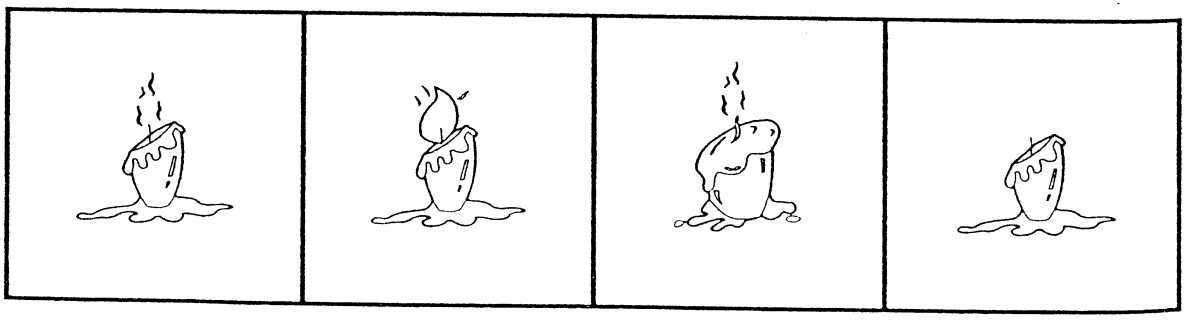

ก ข ค ง

18.

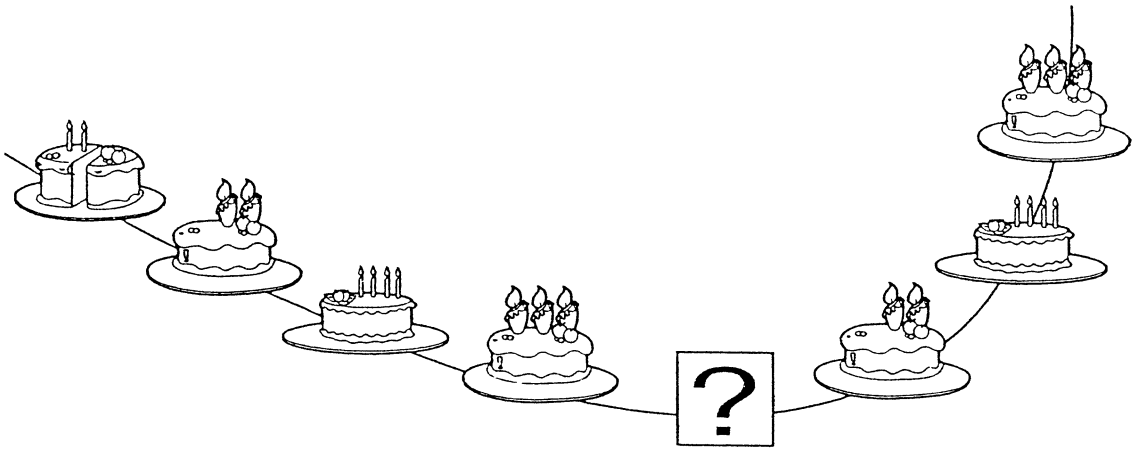

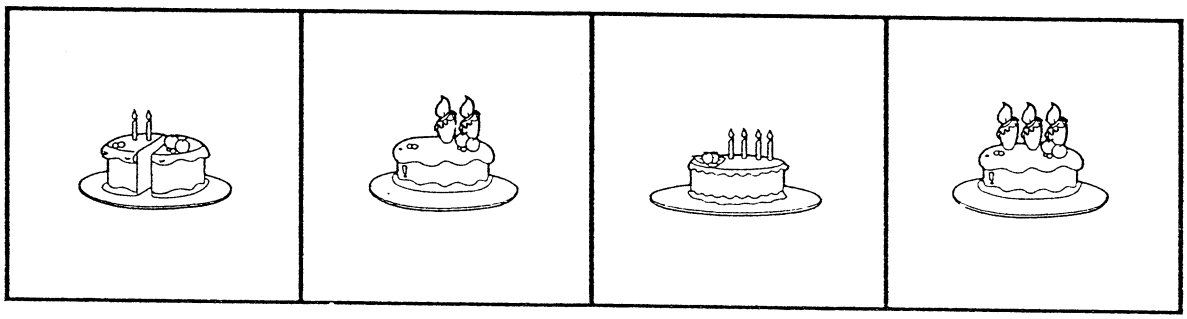

ก ข ค ง

19.

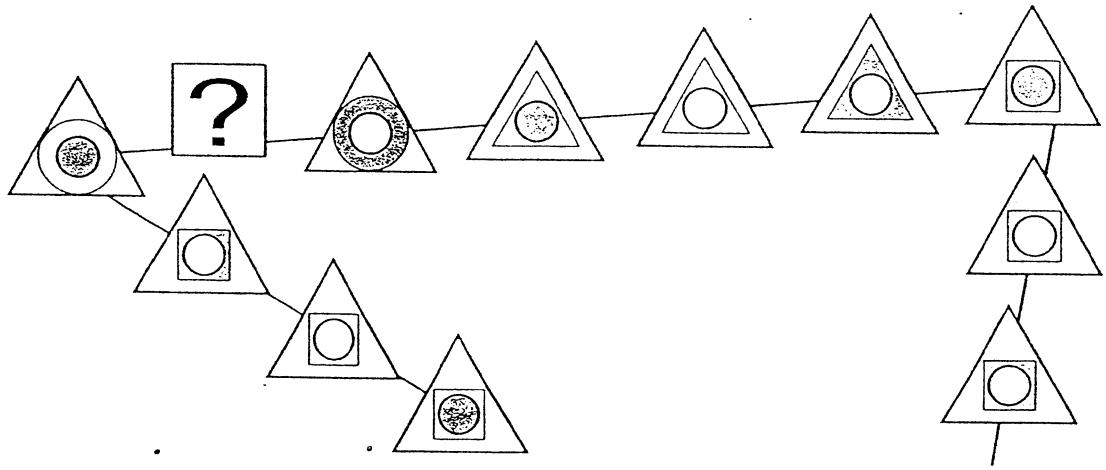

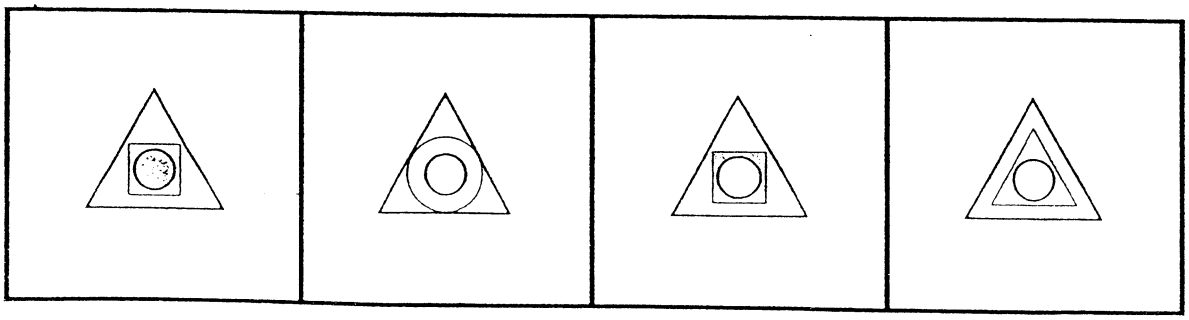

ก ข ค ง

จงขีด / ข้อที่พับแล้วได้กล่องเหมือนภาพในช่องแรก

20.

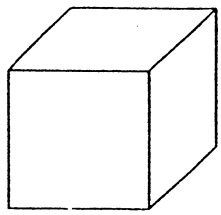

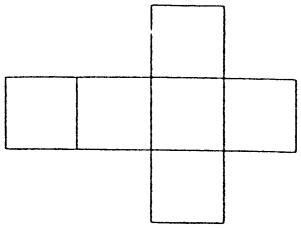

ก

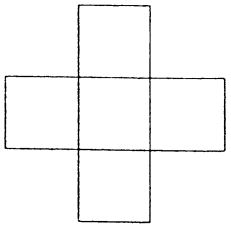

ข

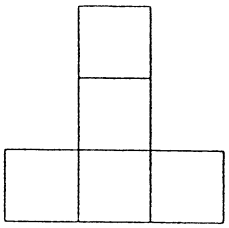

ค

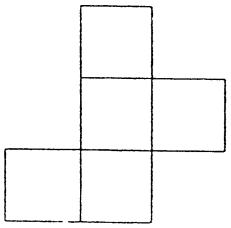

ง

21.

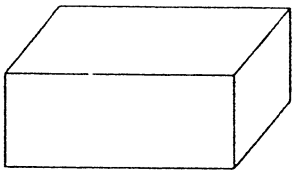

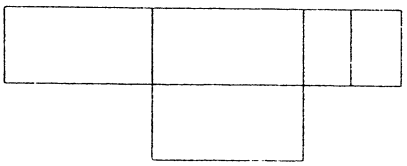

ก

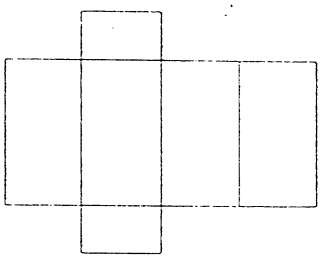

ข

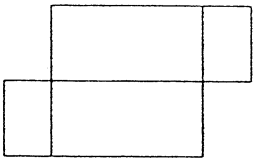

ค

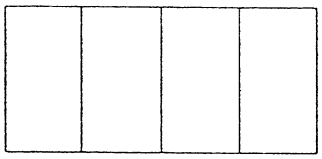

ง

22.

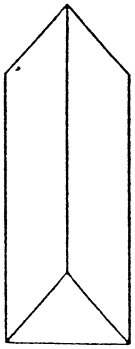

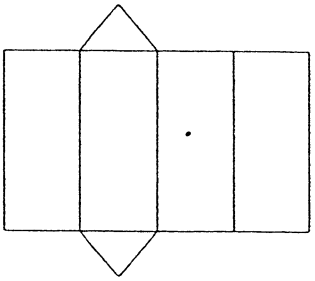

ก

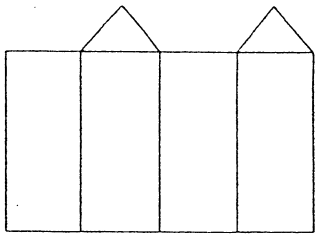

ข

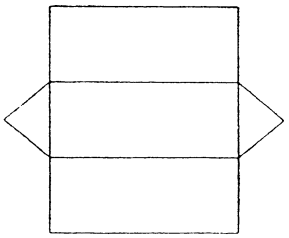

ค

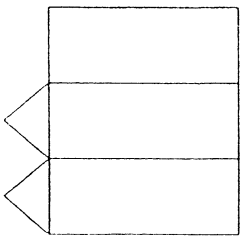

ง

23

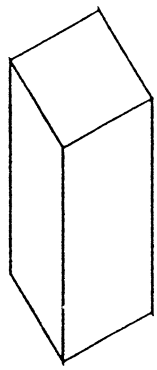

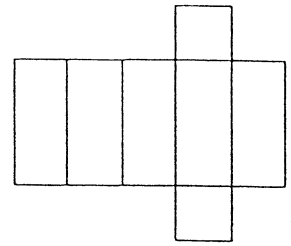

ก

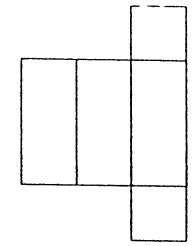

ข

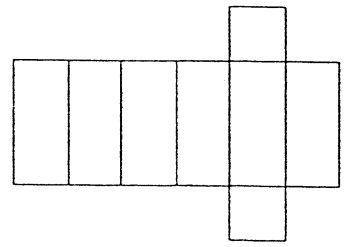

ค

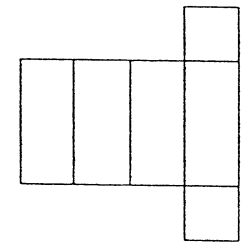

ง

24

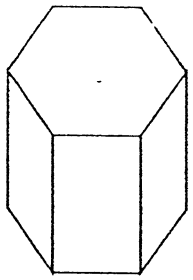

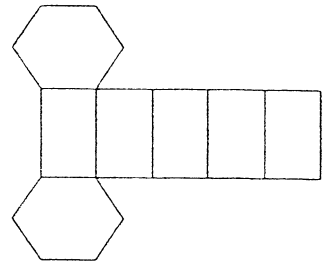

ก

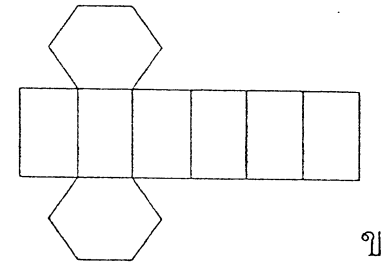

ข

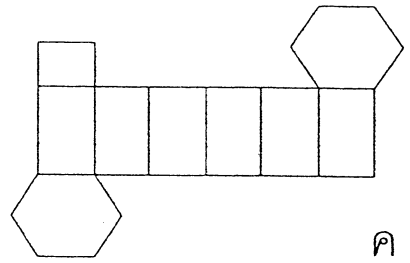

ค

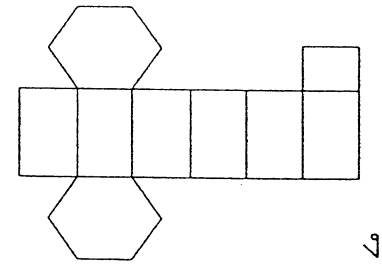

ง

25

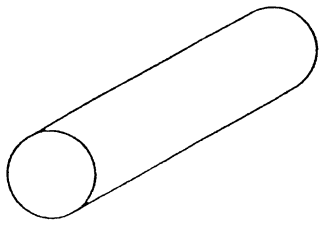

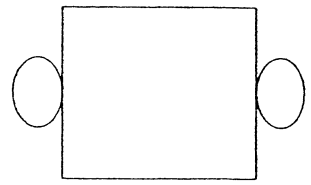

ก

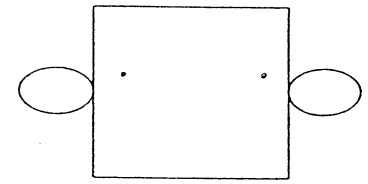

ข

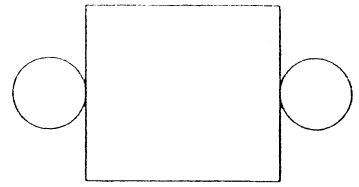

ค

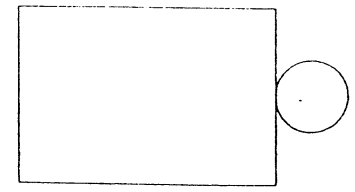

ง

26

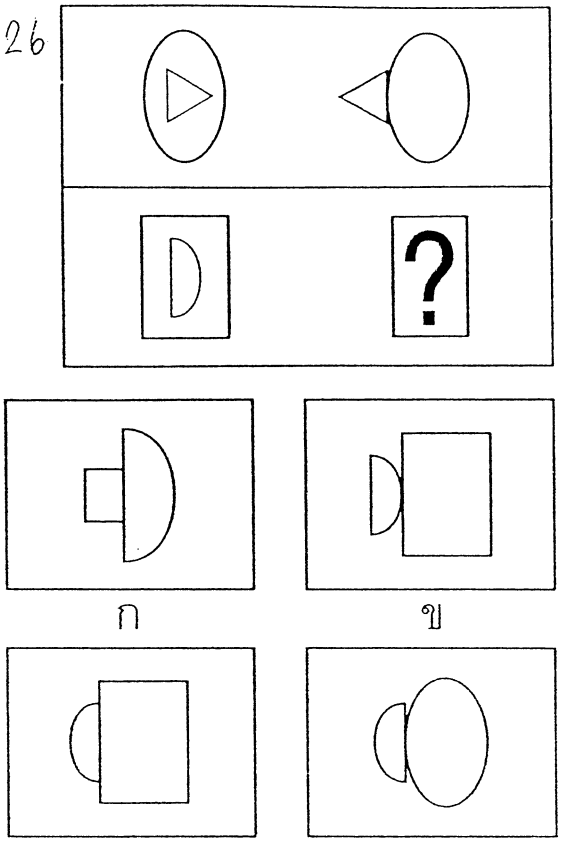

27

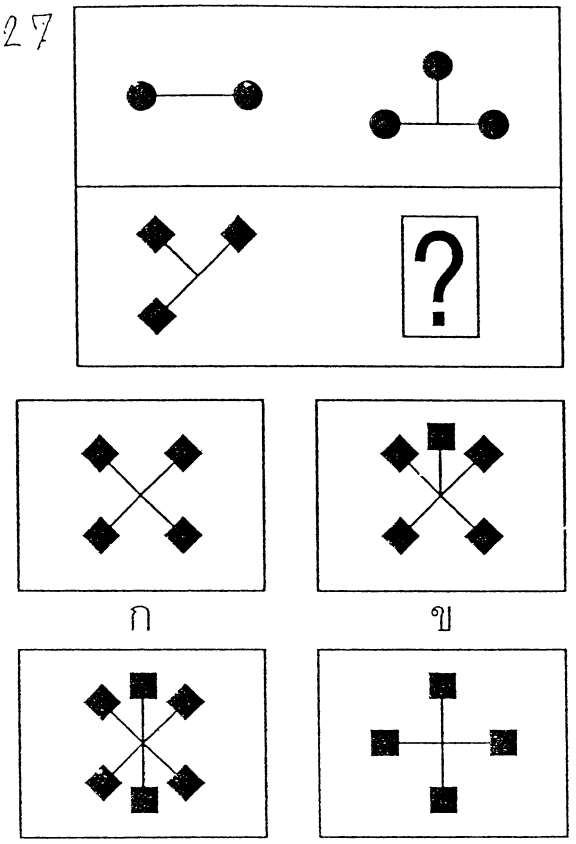

28

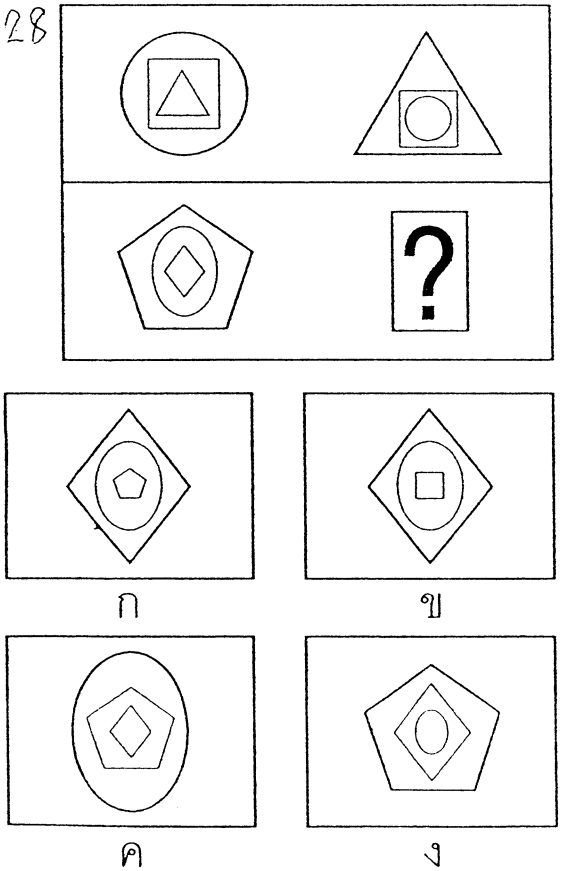

29

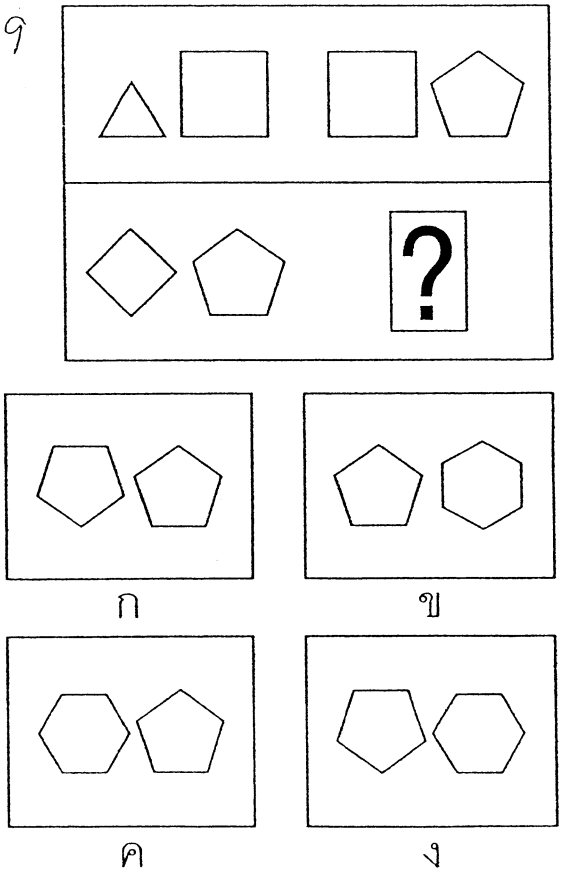

30

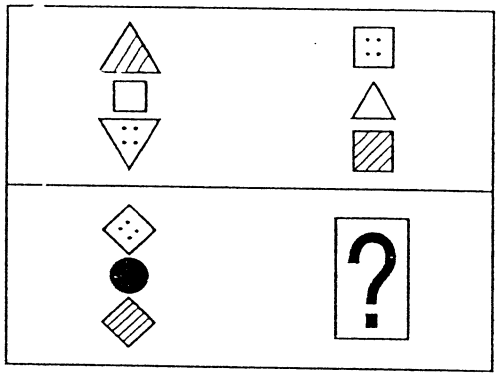

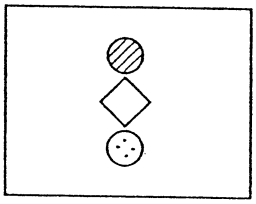

ก

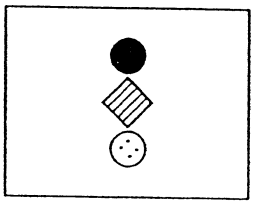

ข

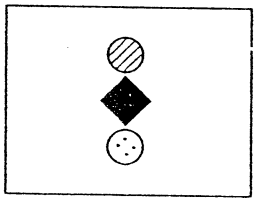

ค

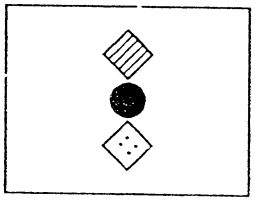

ง

31

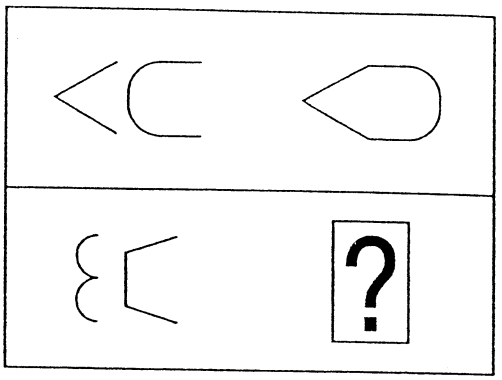

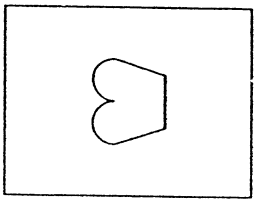

ก

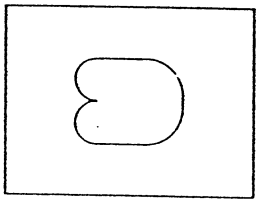

ข

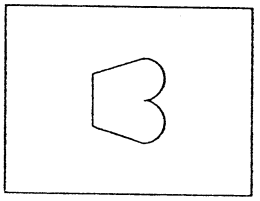

ค

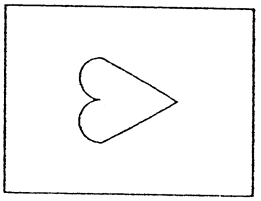

ง

32

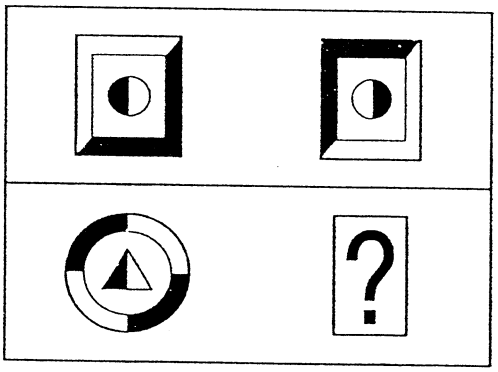

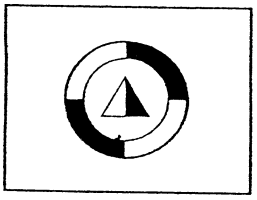

ก

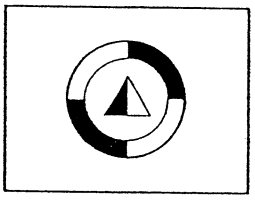

ข

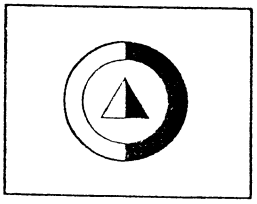

ค

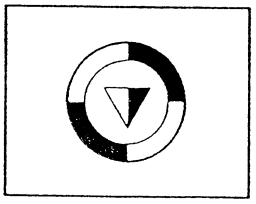

ง

33

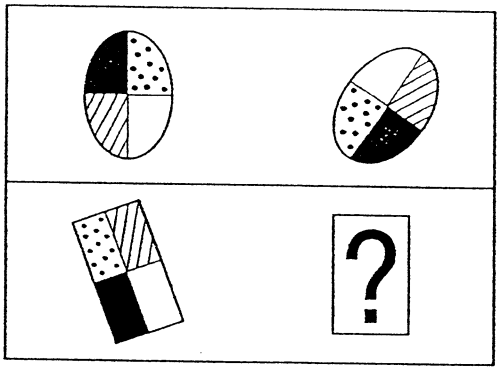

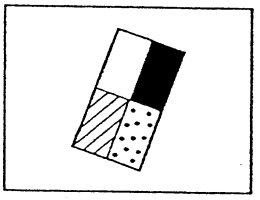

ก

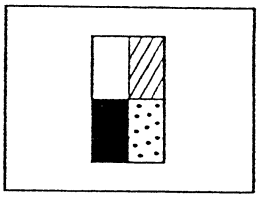

ข

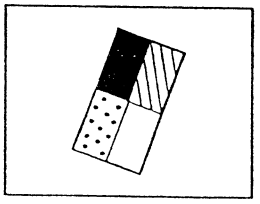

ค

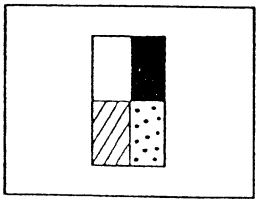

ง