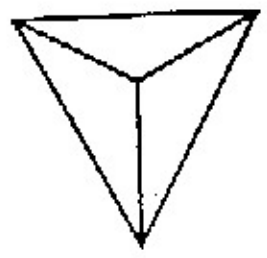

ก.

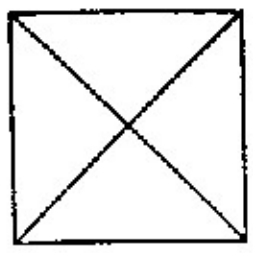

ข.

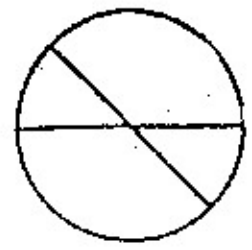

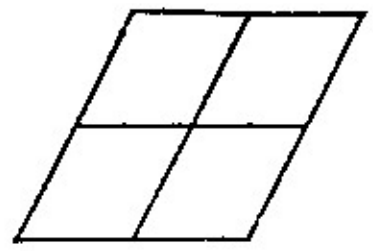

ง.

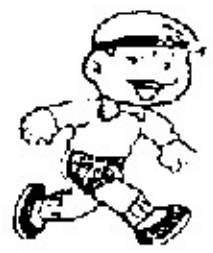

ก.

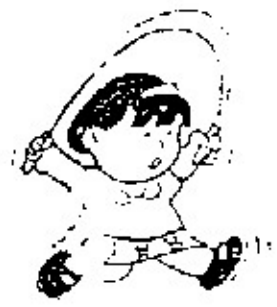

ข.

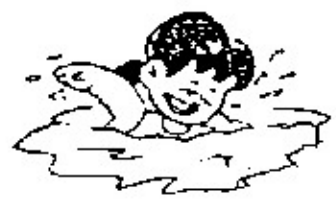

ค.

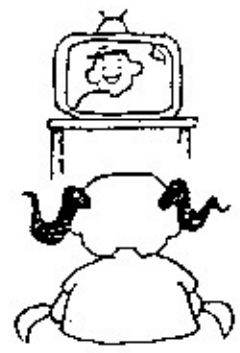

ง.

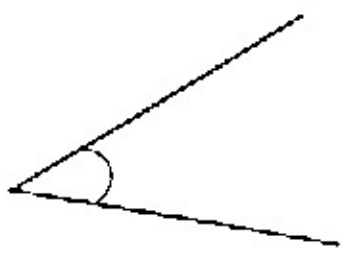

ก.

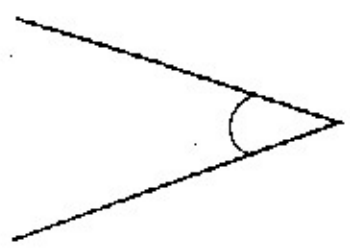

ข.

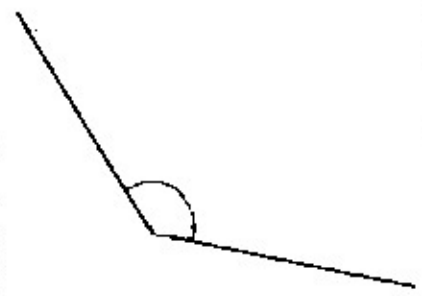

ค

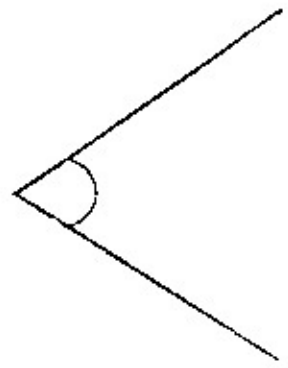

ง.

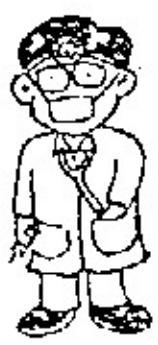

ก.

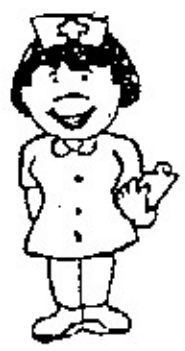

ข.

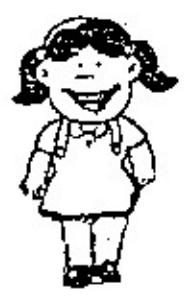

ค.

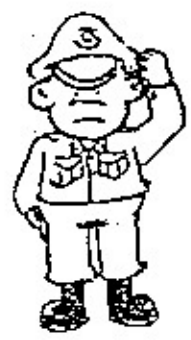

ง.

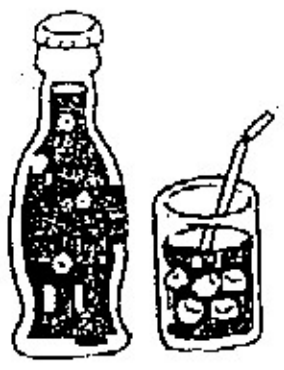

ก.

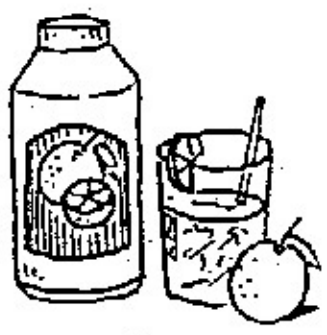

ข.

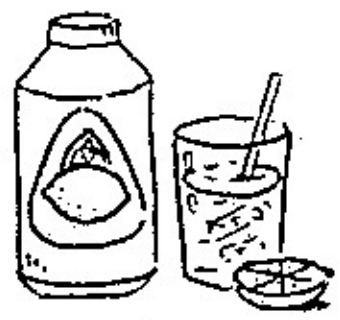

ค.

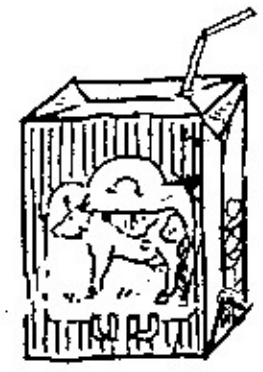

ง.

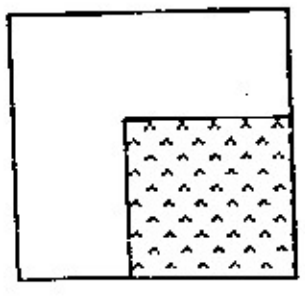

ก.

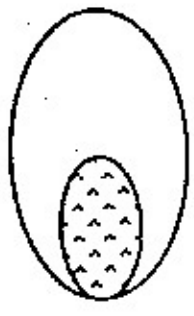

ข.

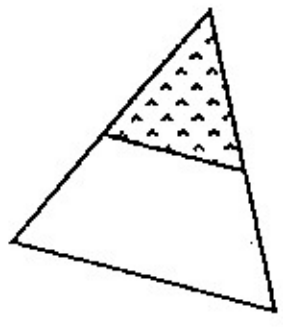

ค.

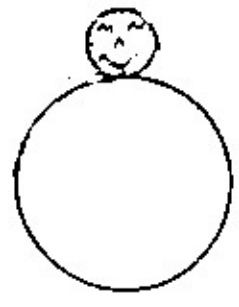

ง.

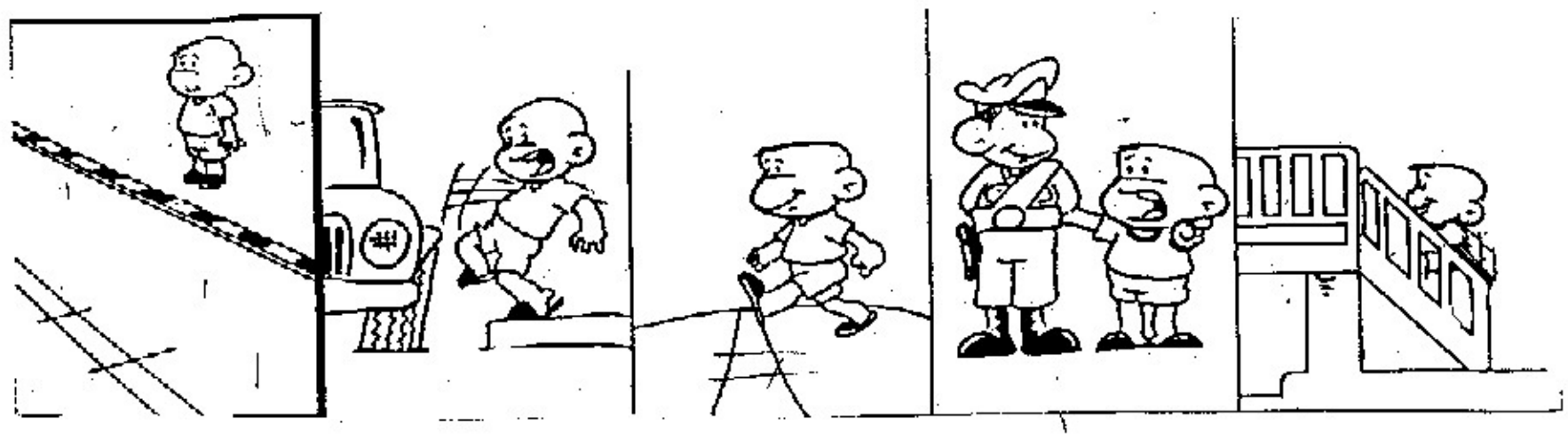

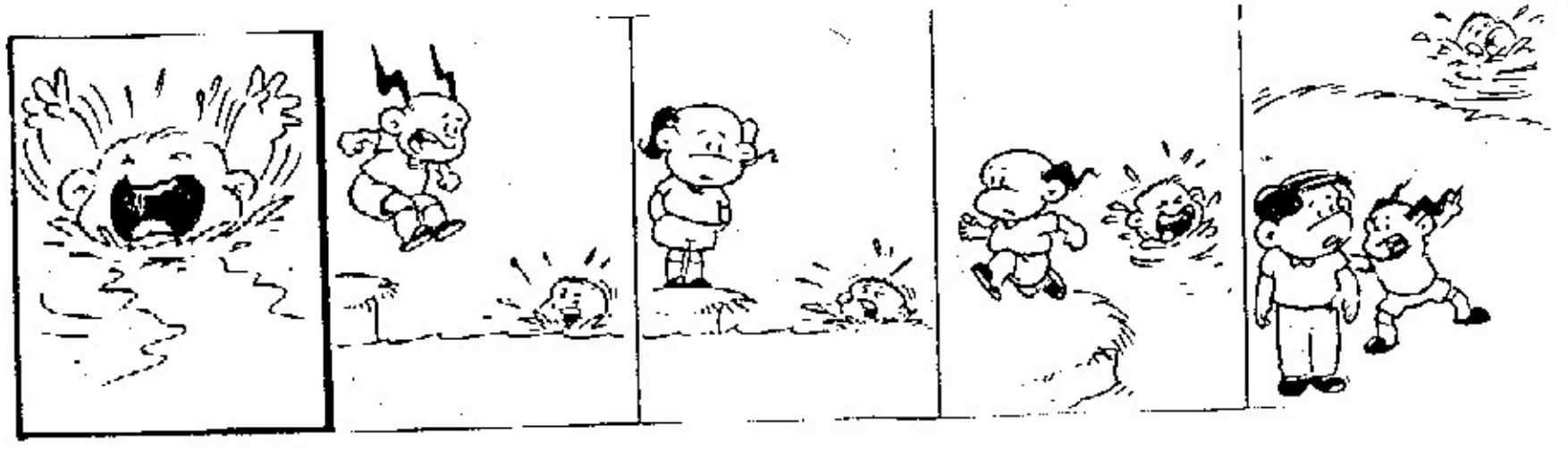

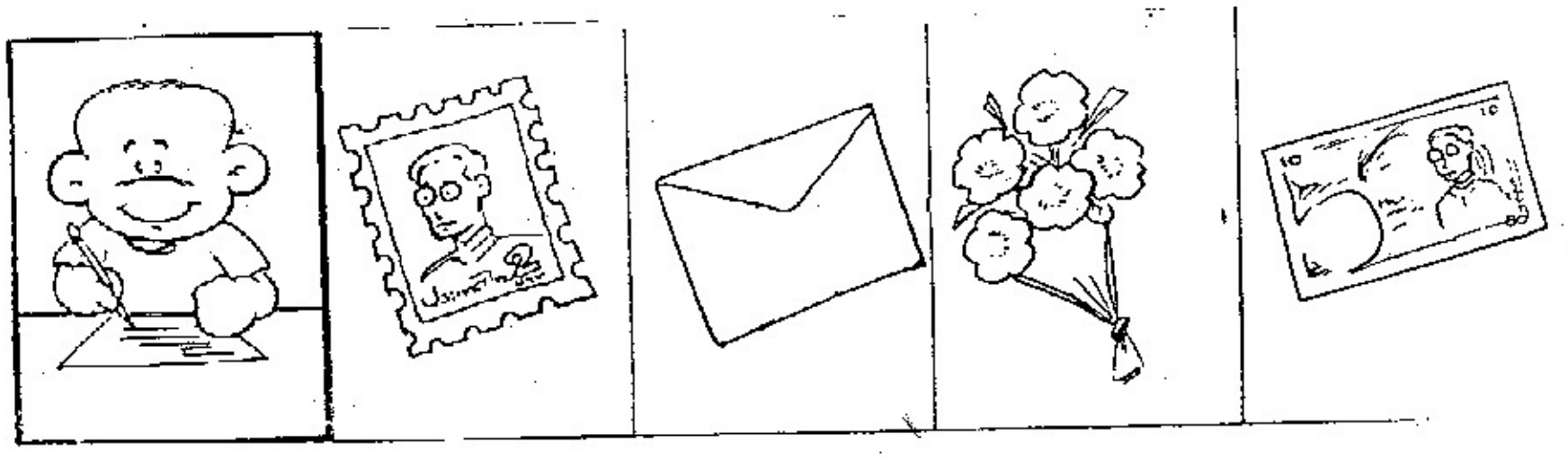

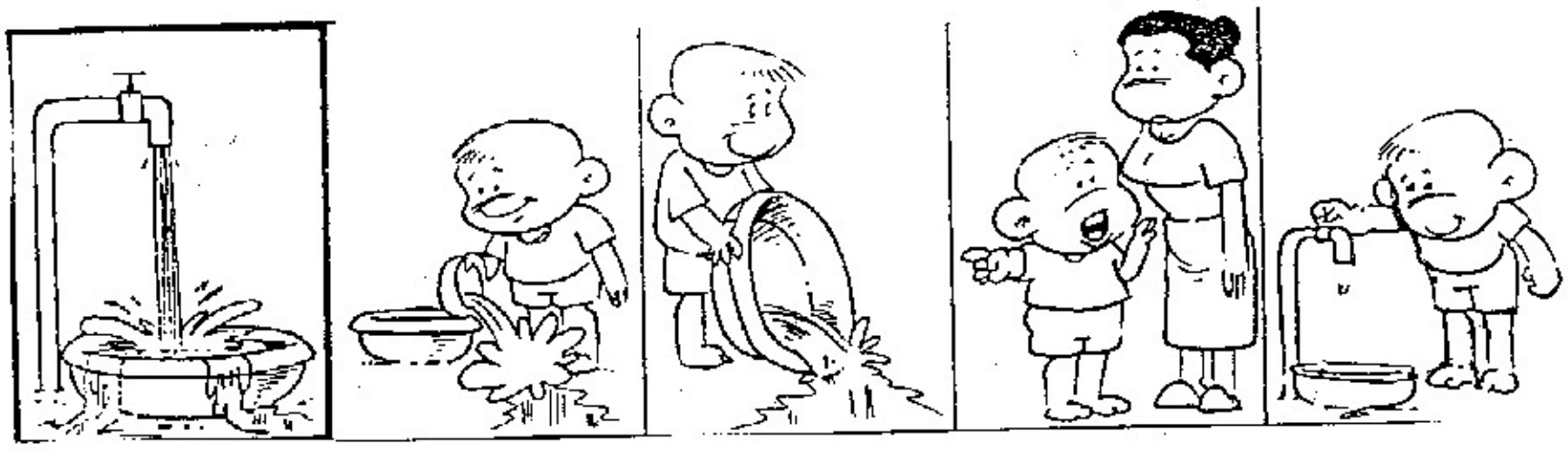

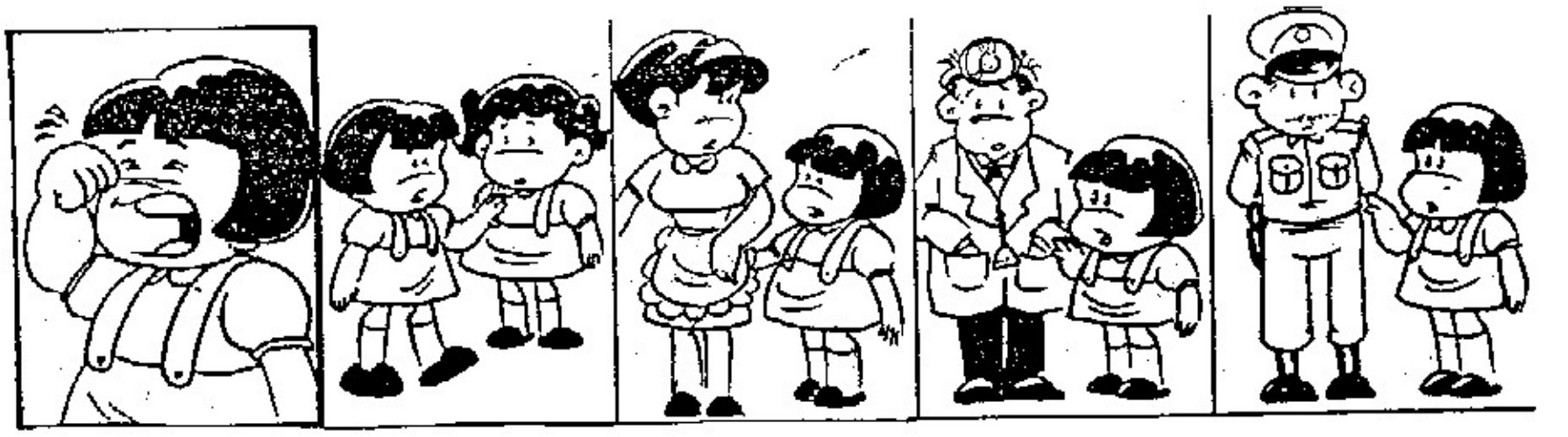

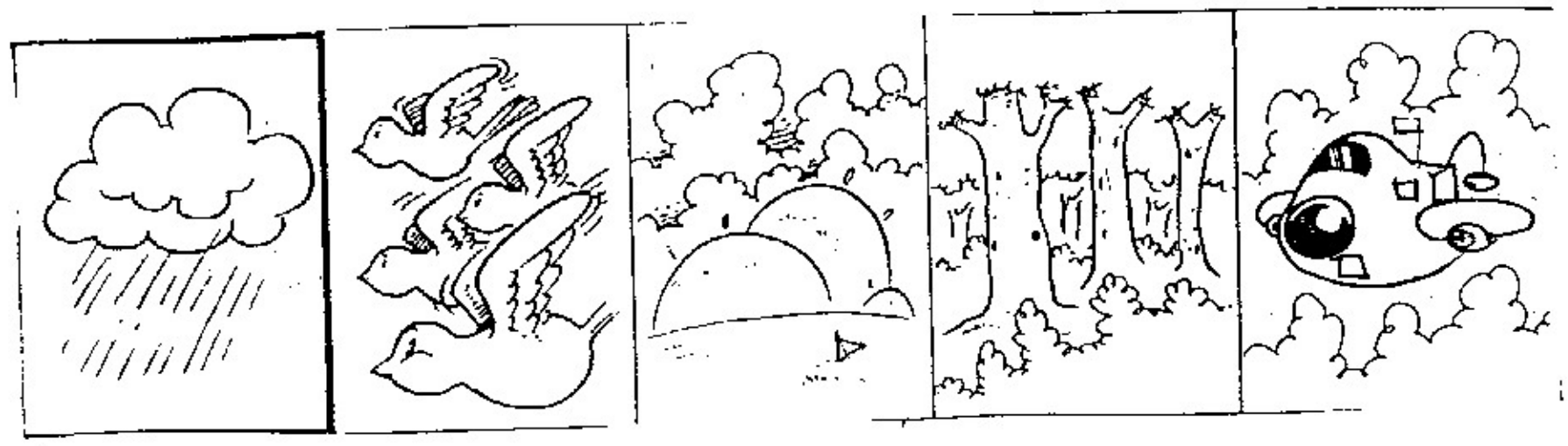

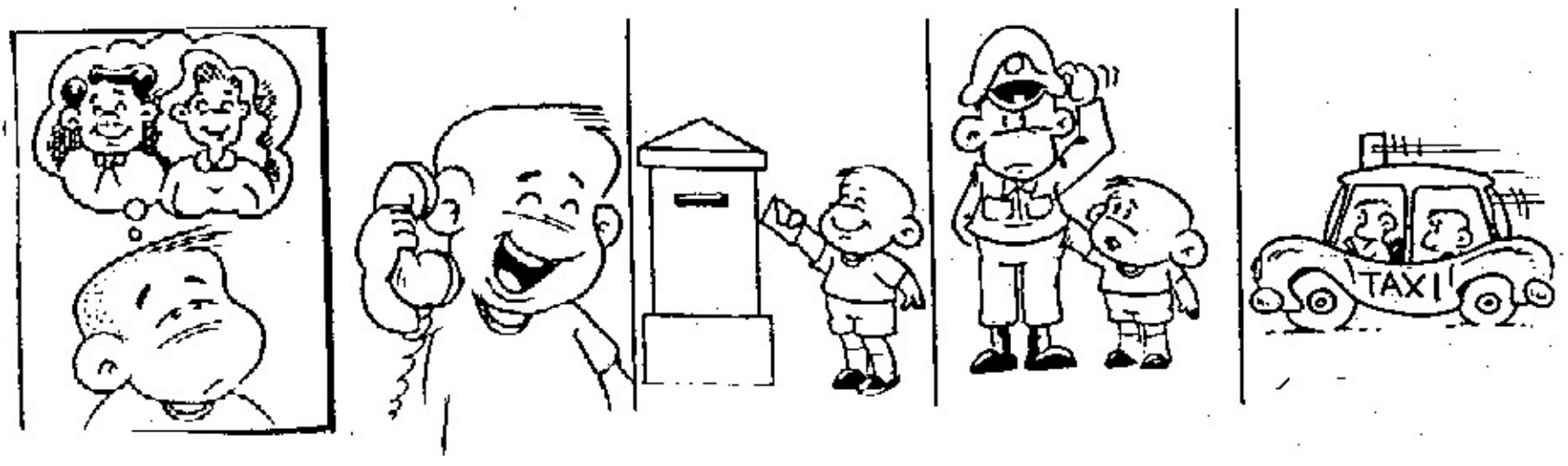

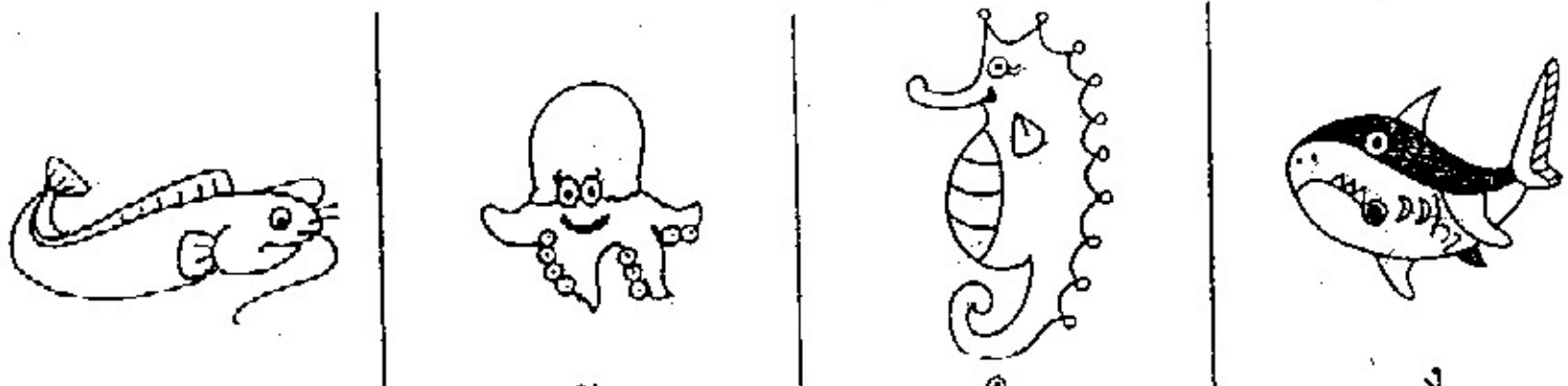

ก. ข. ค. ง.

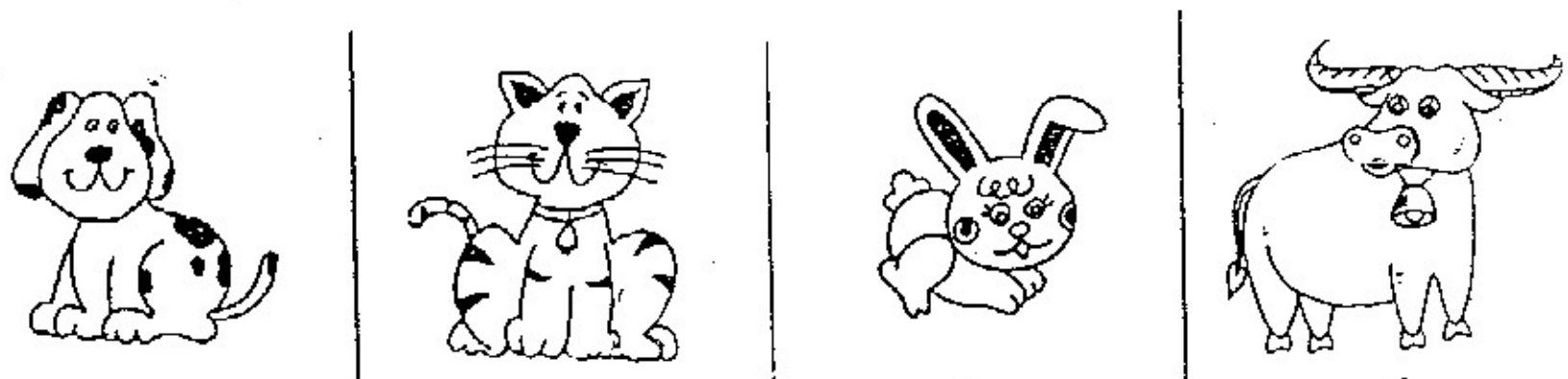

ก. ข. ค. ง.

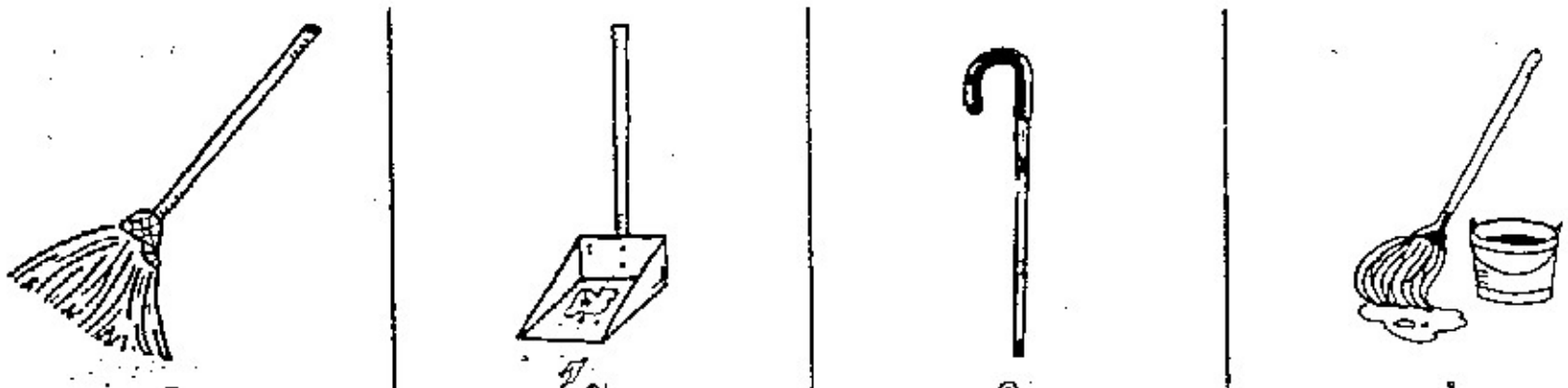

ก. ข. ค. ง.

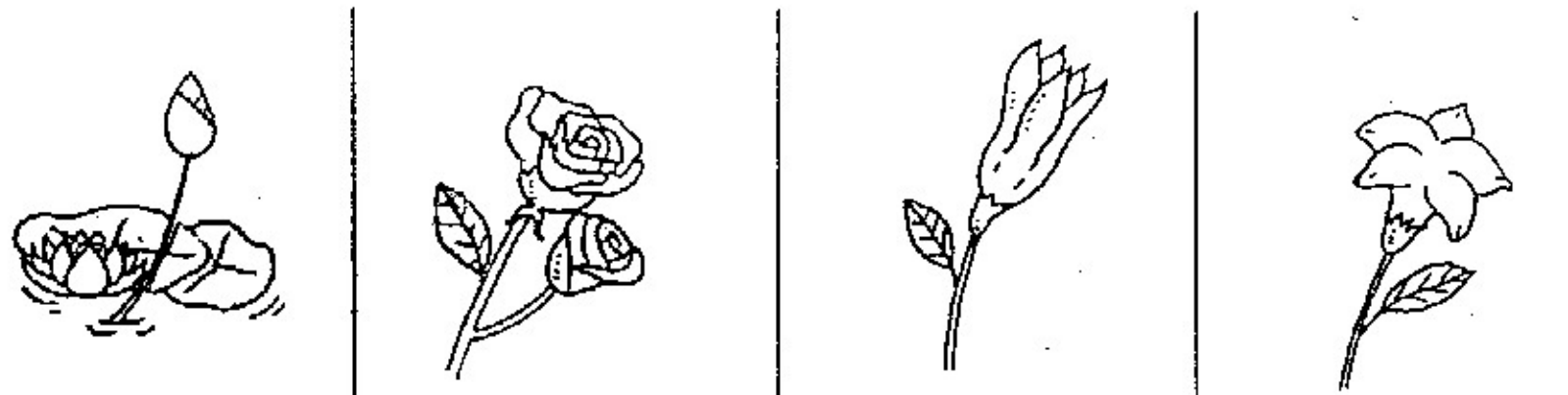

ก. ข. ค. ง.

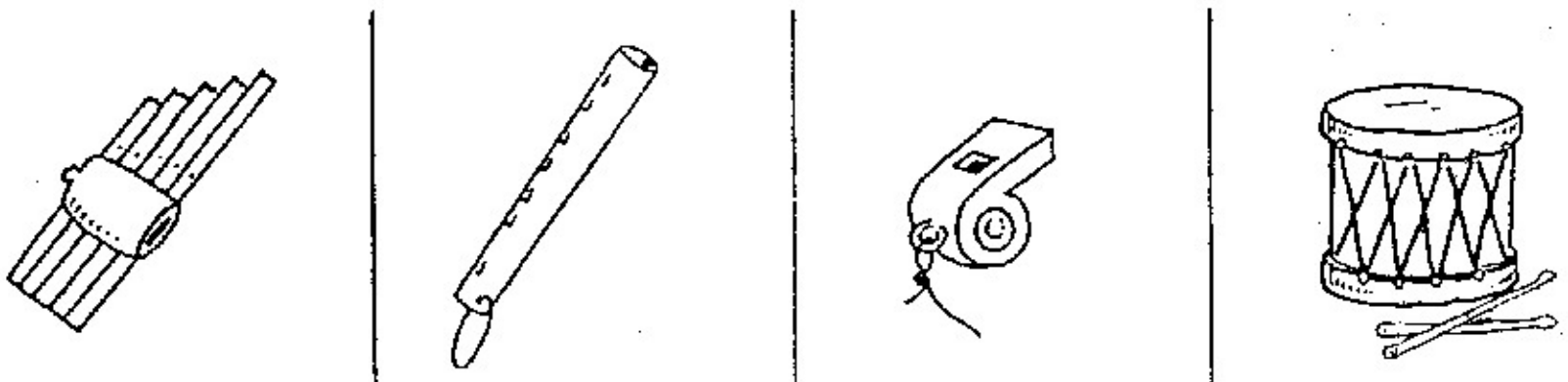

ก. ข. ค. ง.

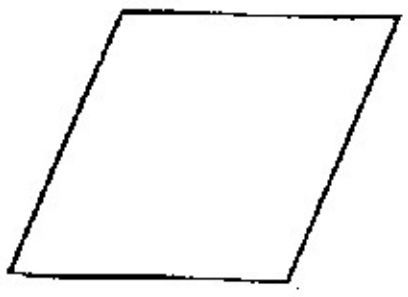

ก.

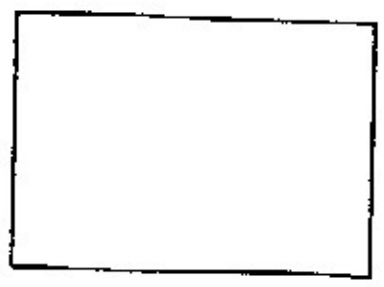

ข.

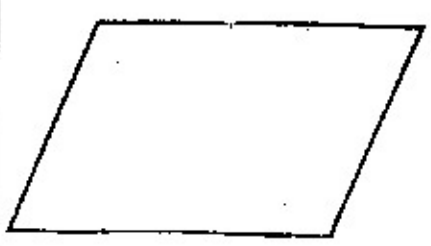

ค.

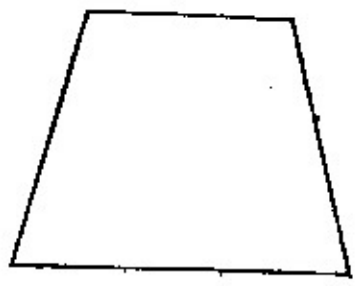

ง.

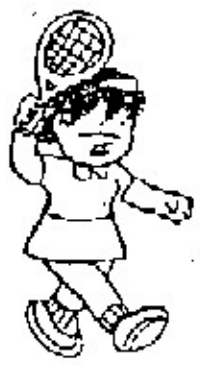

ก.

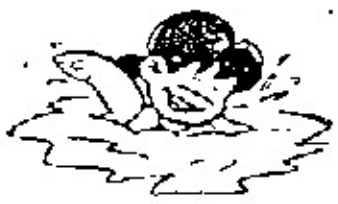

ข.

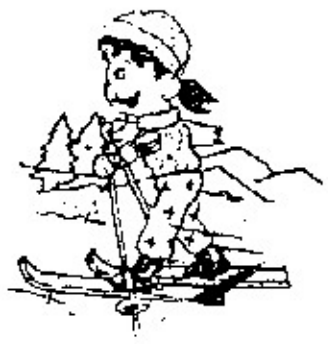

ค.

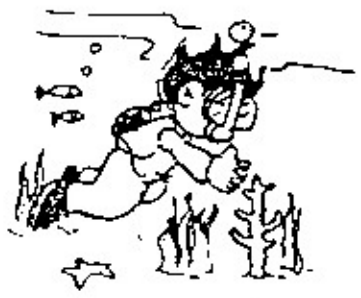

ง.

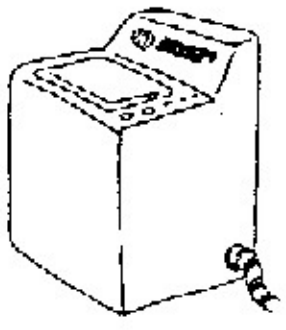

ก.

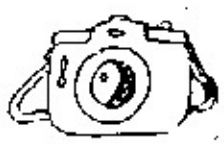

ข.

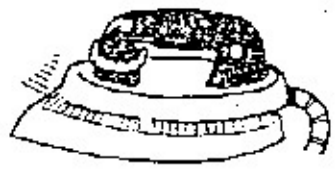

ค.

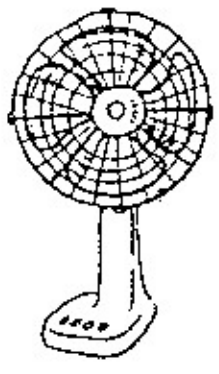

ง.

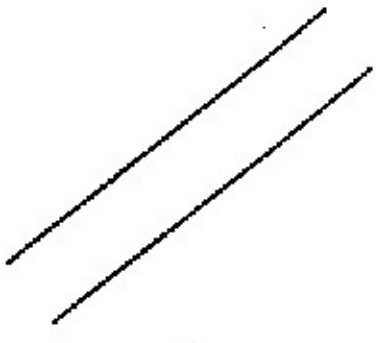

ก.

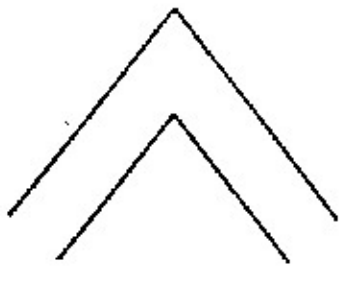

ข.

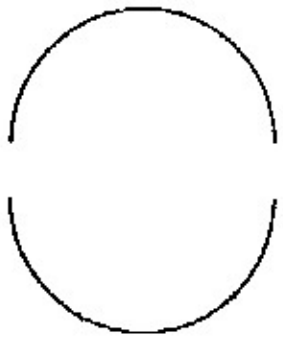

ค.

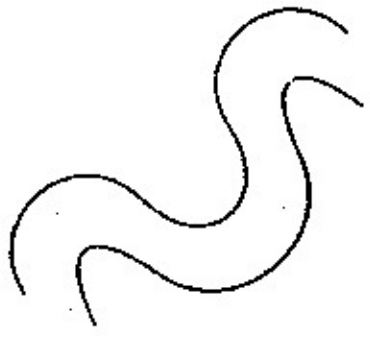

ง.

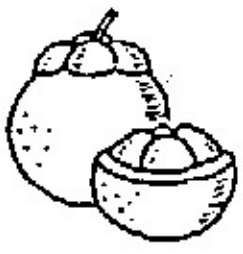

ก.

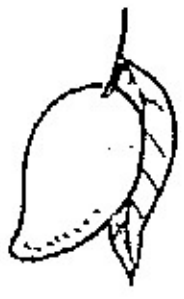

ข.

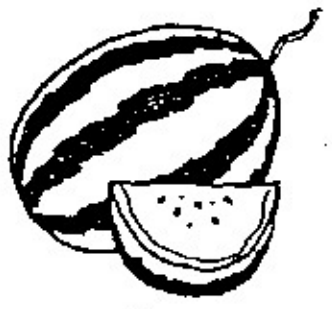

ค.

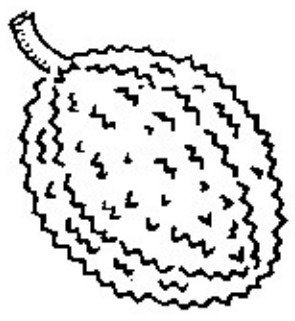

ง.

แบบความสัมพันธ์ต่อเนื่อง

<u>คำชี้แจง</u> ข้อสอบจะเป็นแบบกำหนดชุดของภาพที่เป็นตัวเลขหรือสัญลักษณ์ที่มีความสัมพันธ์กัน โดยเว้นว่างในทางตำแหน่งไว้ในฐานที่เข้าใจ ให้หาว่าภาพในตำแหน่งของเครื่องหมาย คือข้อใด

1.

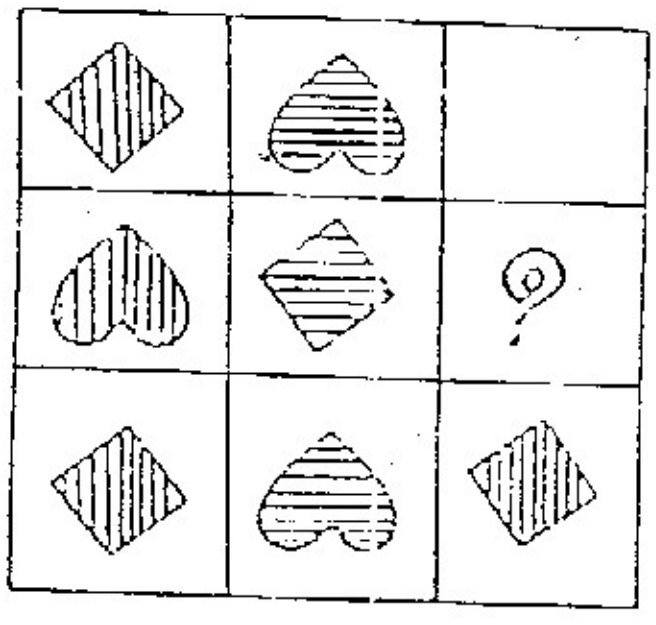

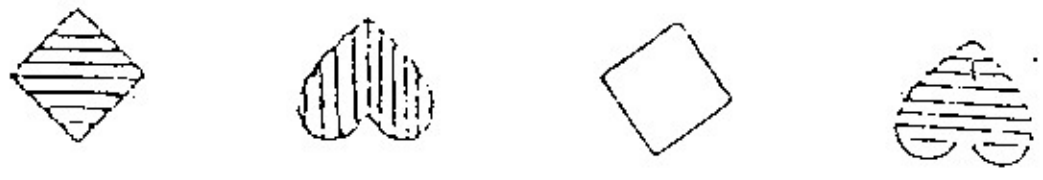

ก. ข. ค. ง.

2.

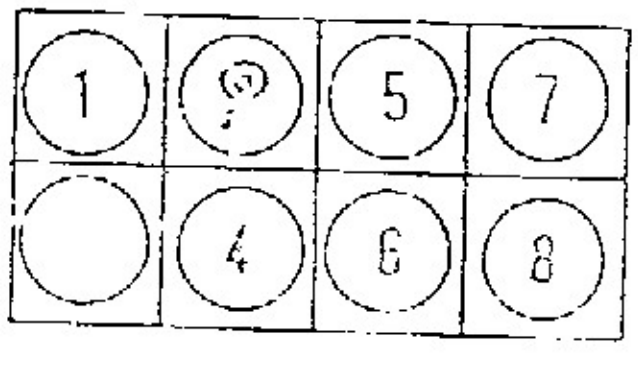

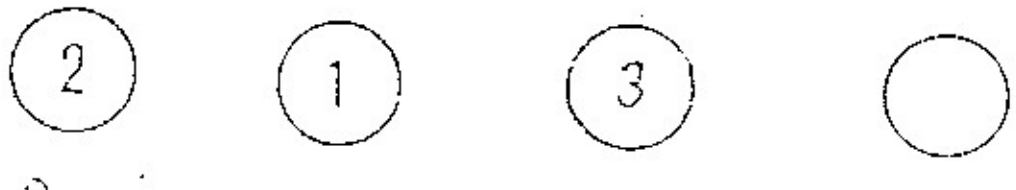

ก. ข. ค. ง.

3.

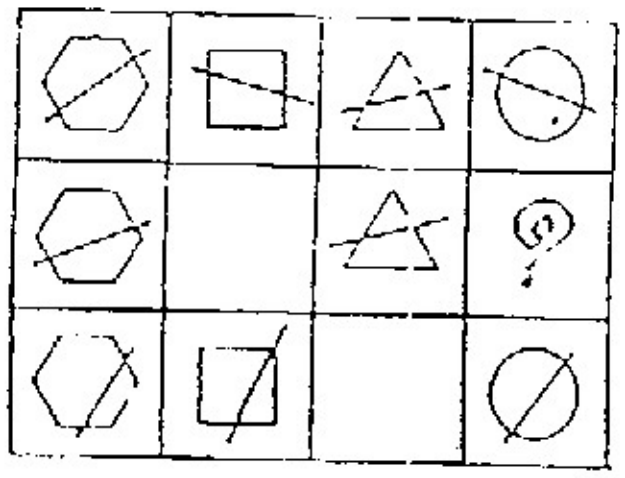

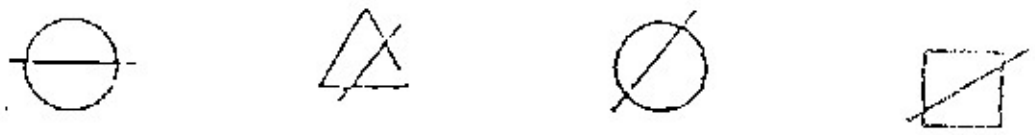

ก. ข. ค. ง.

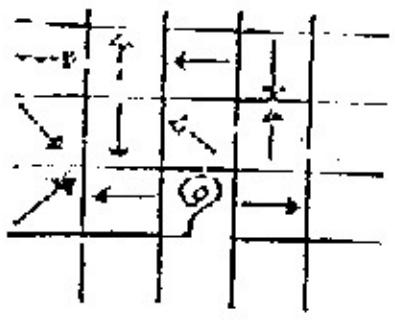

ก. ข. ค. ง. จ.

5. 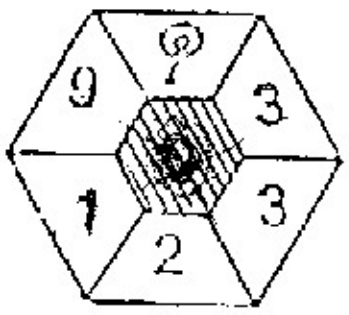

1 2 3 6 9

ก. ข. ค. ง. จ.

6. 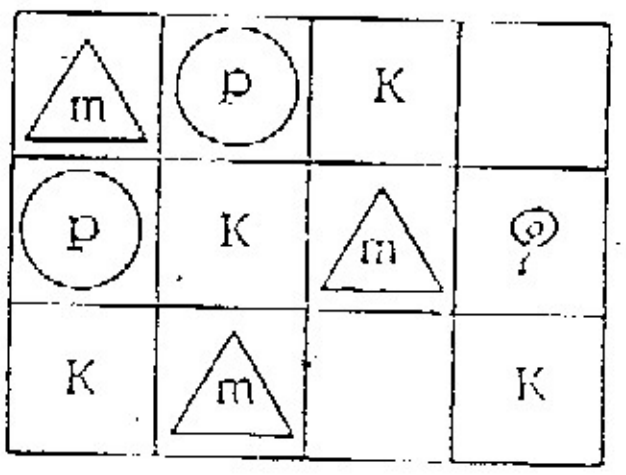

ก. ข. ค. ง. จ.

7. 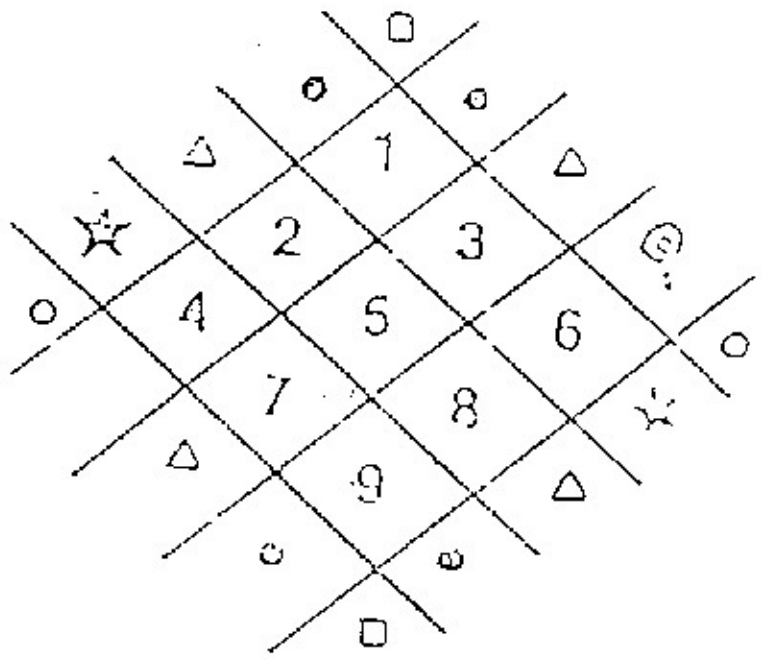

ก. ข. ค. ง. จ.

8. 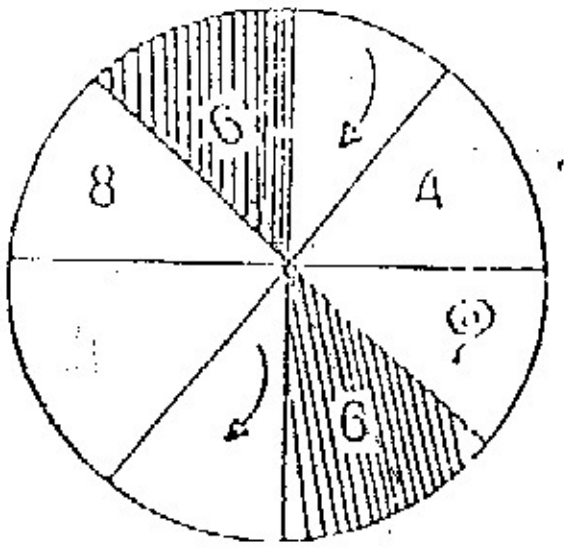

4 5 8 9

ก. ข. ค. ง. จ.

9. 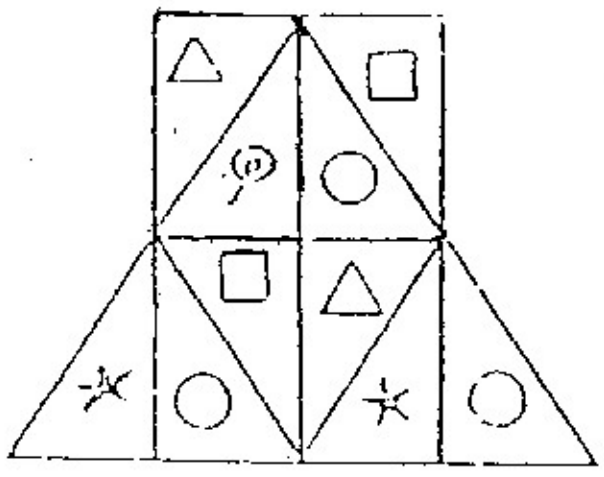

ก. ข. ค. ง. จ.

10. 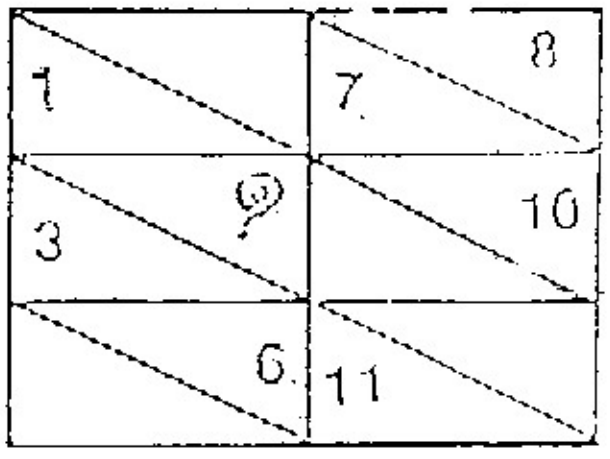

2	4	5	9	12
ก.	ข.	ค.	ง.	จ.