ภาพไม่เข้าพวก

คำชี้แจง ให้พิจารณาภาพทั้ง 5 ภาพในแต่ละข้อ ดูว่าภาพใดมีคุณลักษณะไม่เหมือนภาพอื่น ๆ

(1)

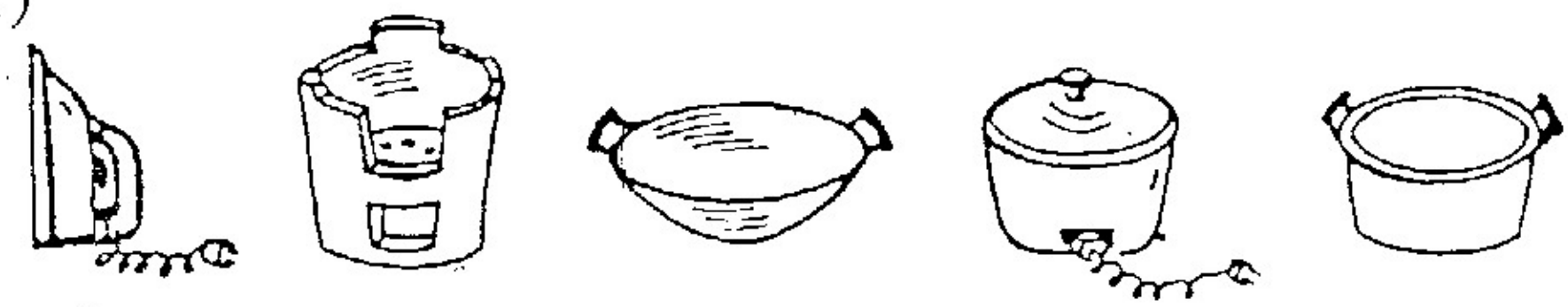

ก ข ค ง จ

(2)

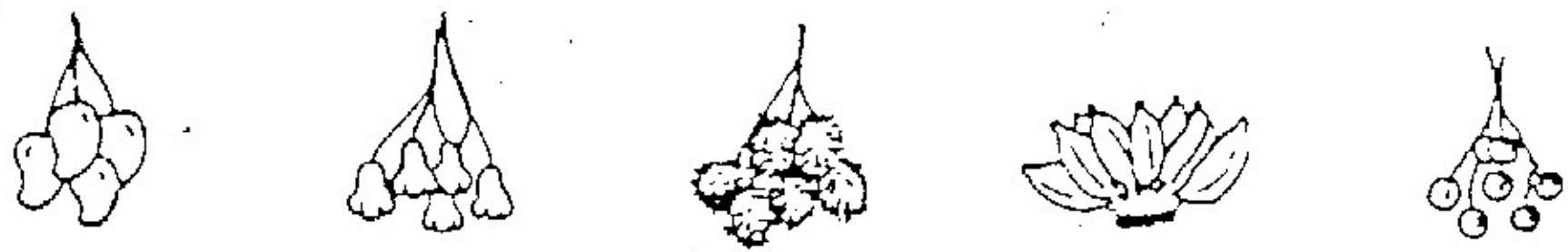

ก ข ค ง จ

(3)

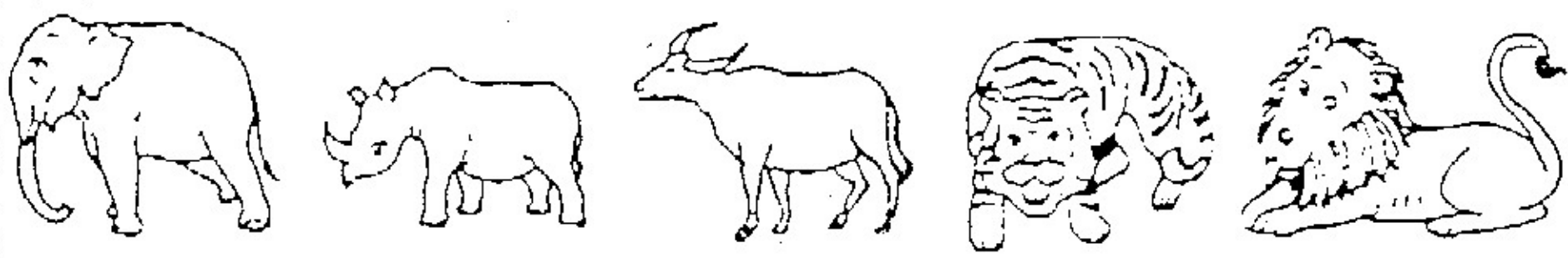

ก ข ค ง จ

(4)

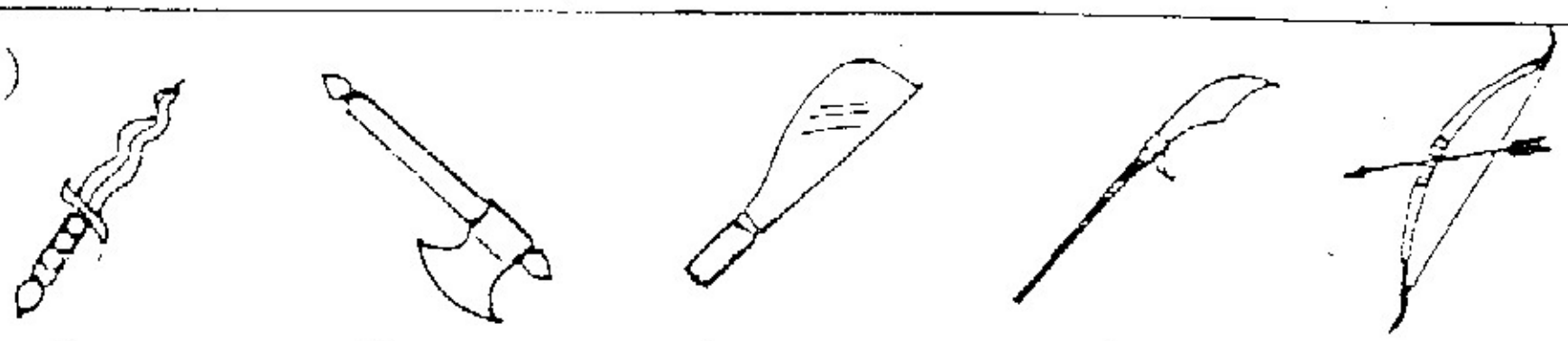

ก ข ค ง จ

(5)

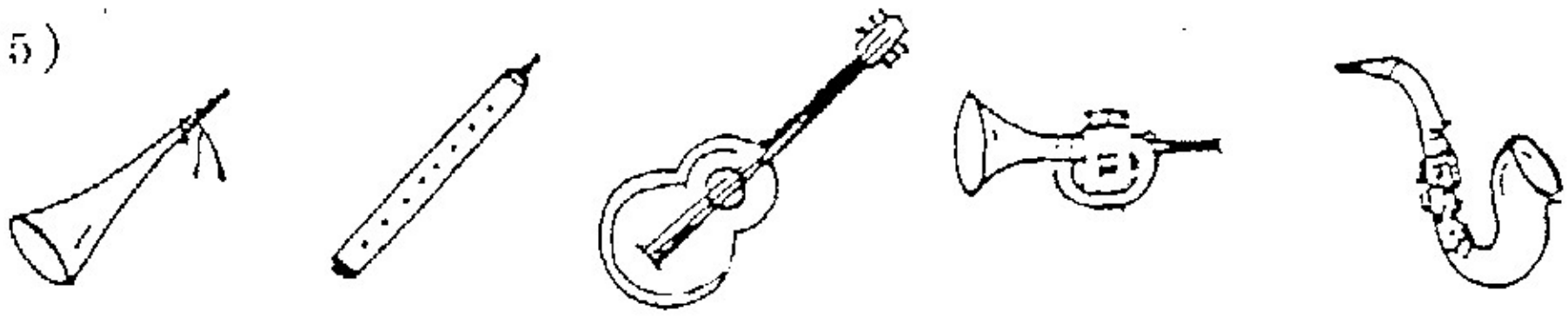

ก ข ค ง จ

(6)

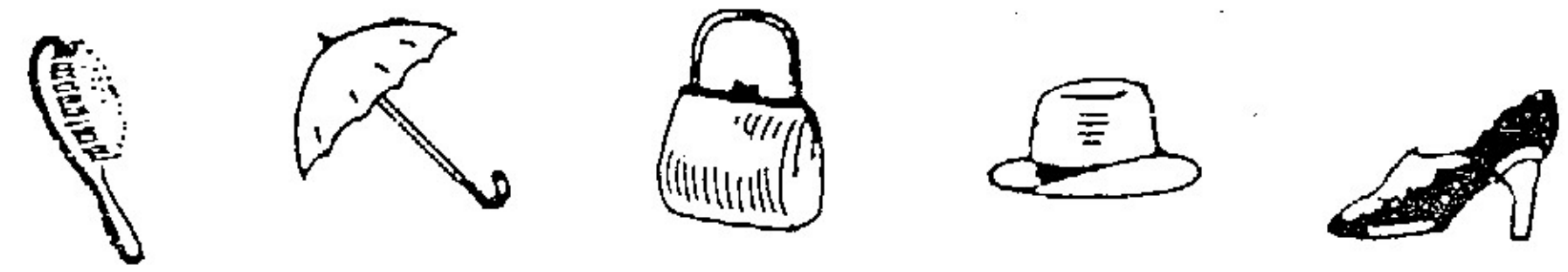

ก ข ค ง จ

(7)

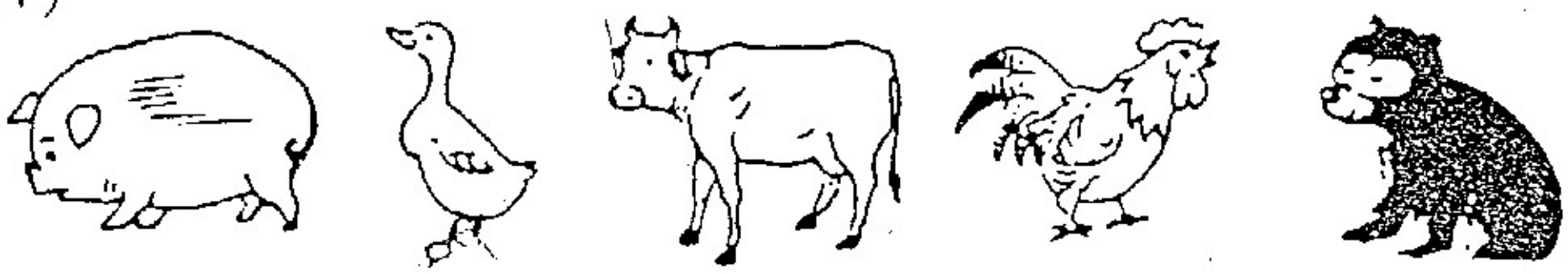

ก ข ค ง จ

(8)

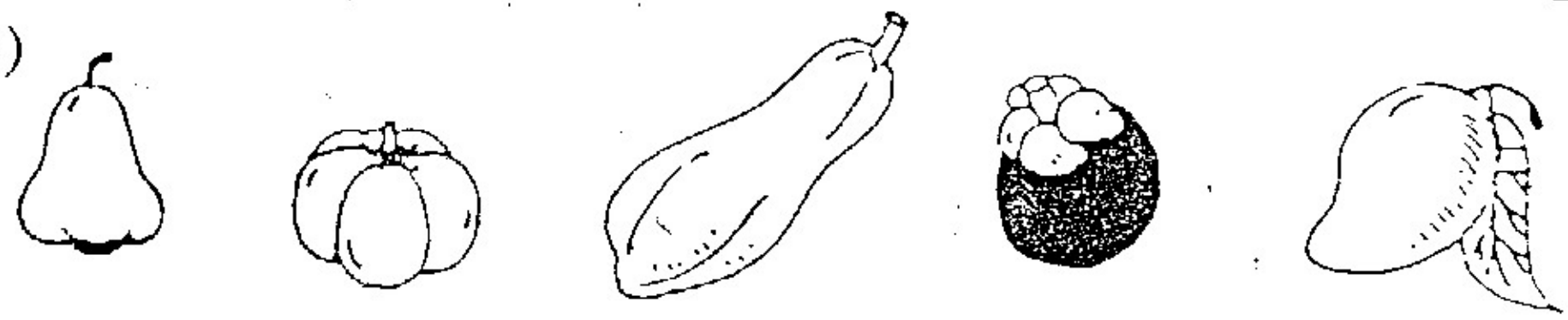

ก ข ค ง จ

(9)

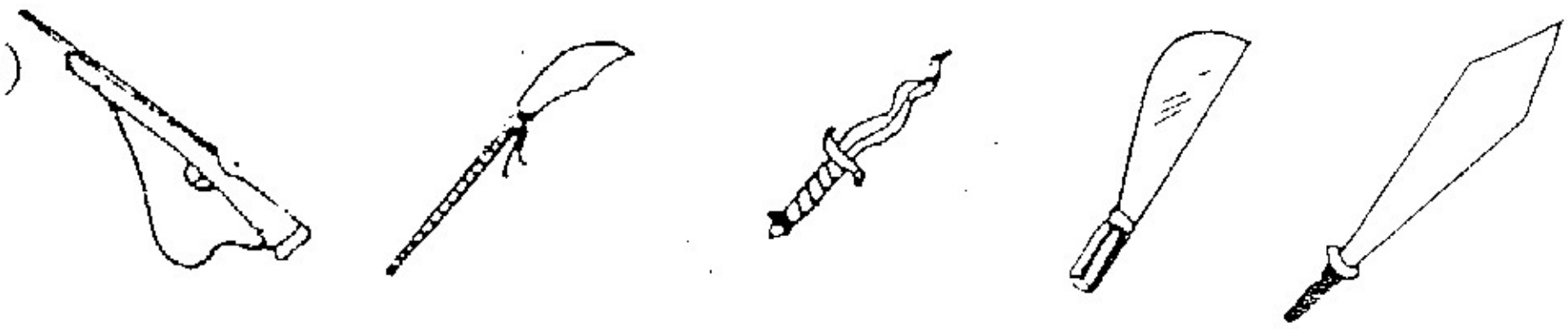

ก ข ค ง จ

(10)

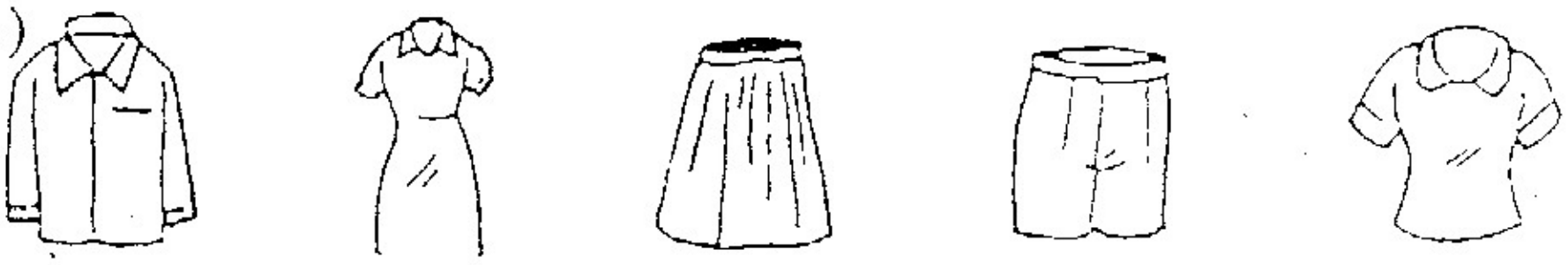

ก ข ค ง จ

(11)

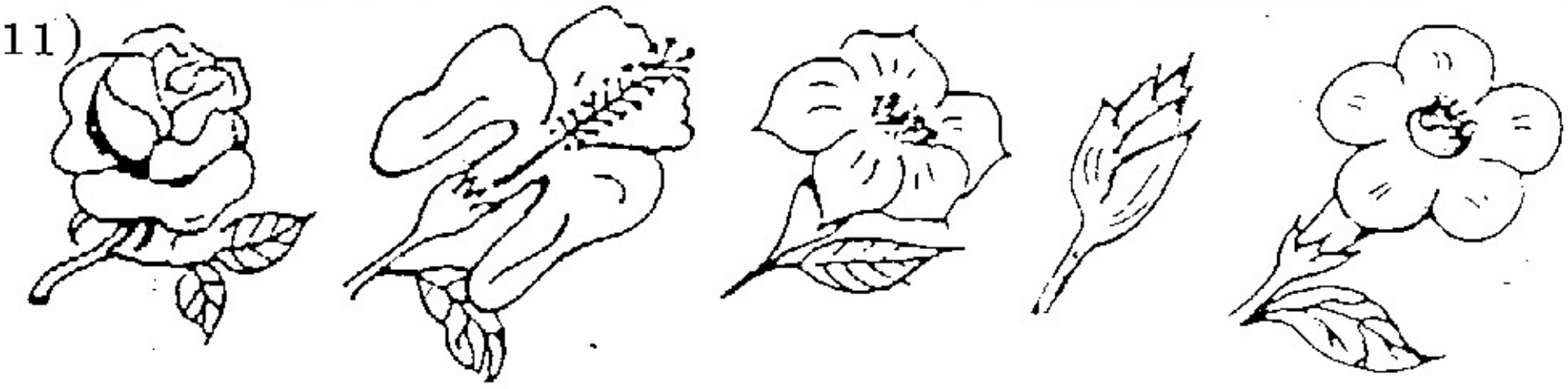

ก ข ค ง จ

(12)

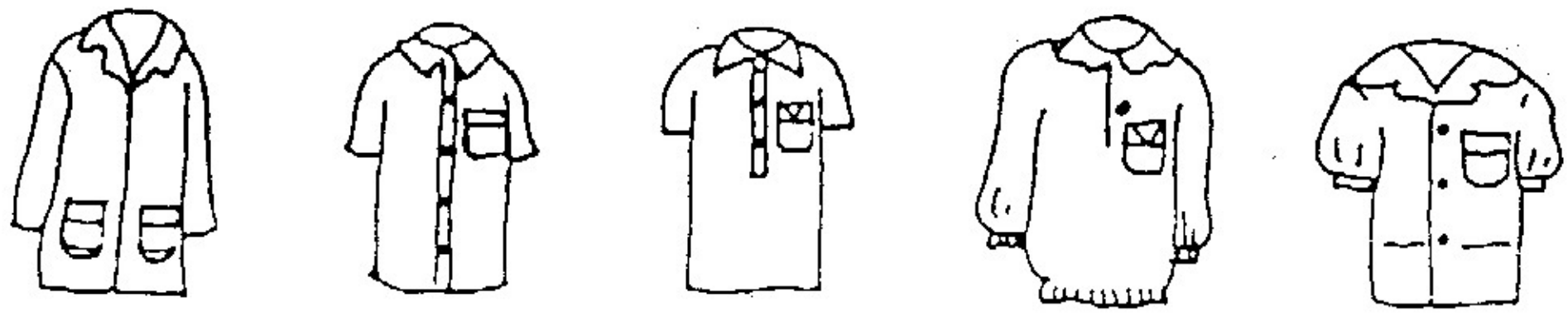

ก ข ค ง จ

(13)

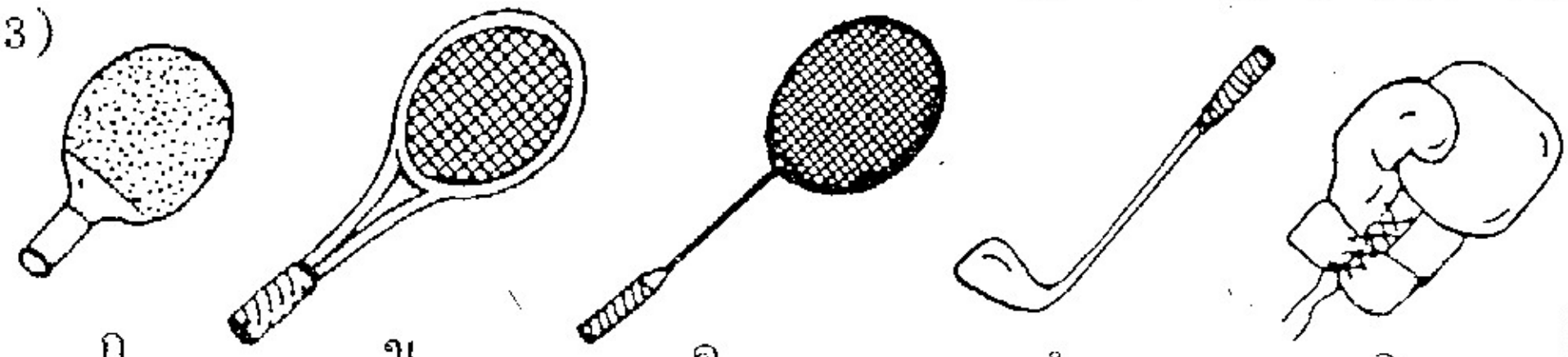

ก ข ค ง จ

(14)

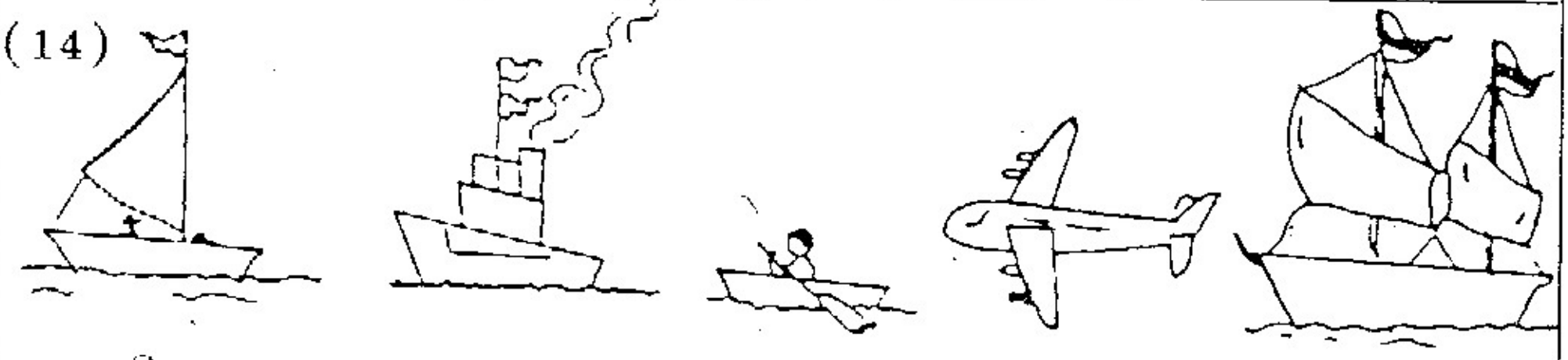

ก ข ค ง จ

(15)

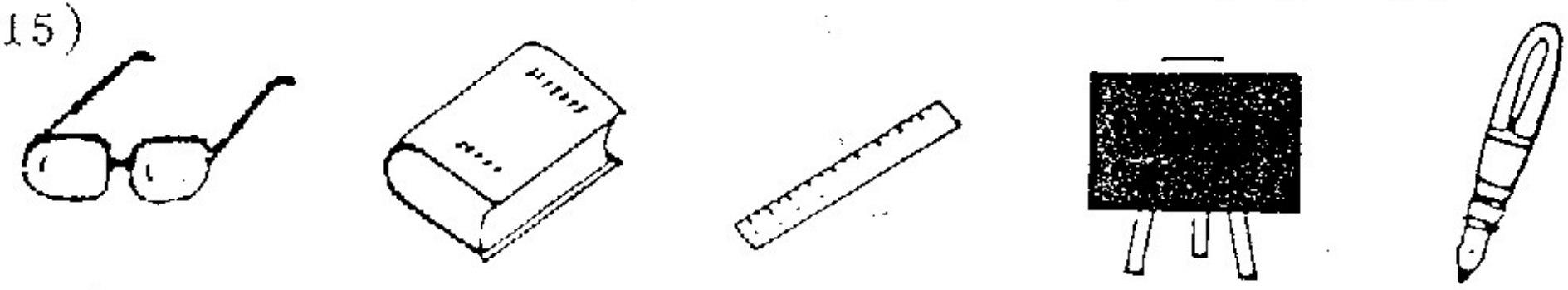

ก ข ค ง จ

(16)

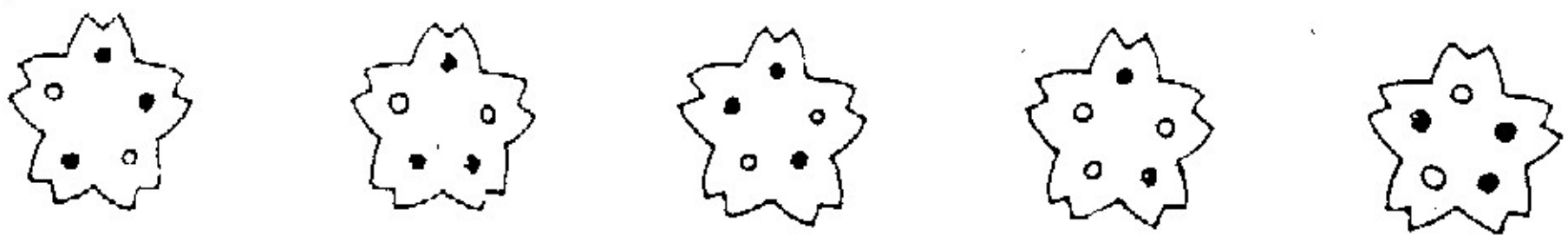

ก ข ค ง จ

(17)

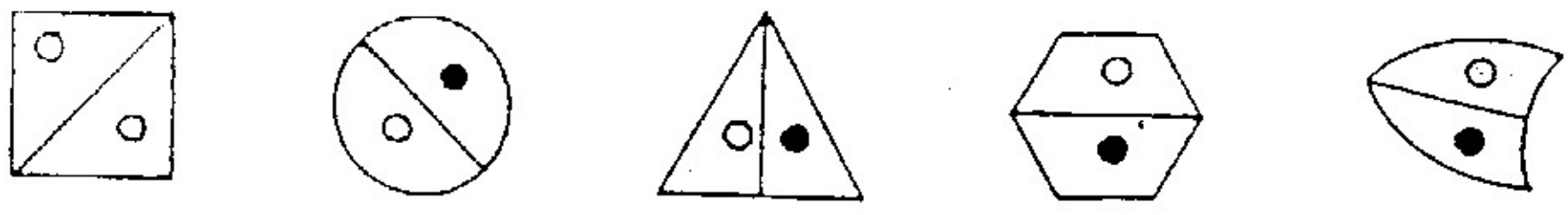

ก ข ค ง จ

(18)

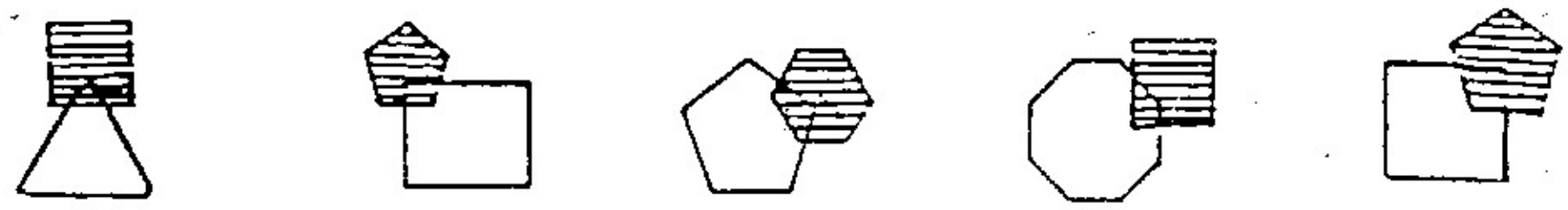

ก ข ค ง จ

(19)

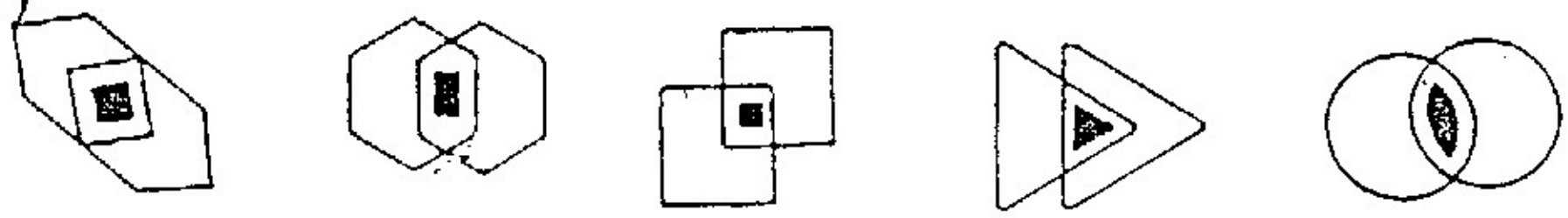

ก ข ค ง จ

(20)

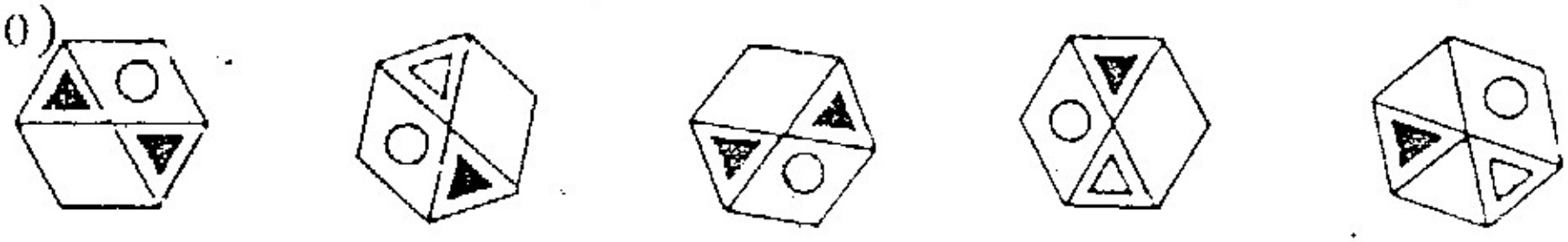

ก ข ค ง จ

(21)

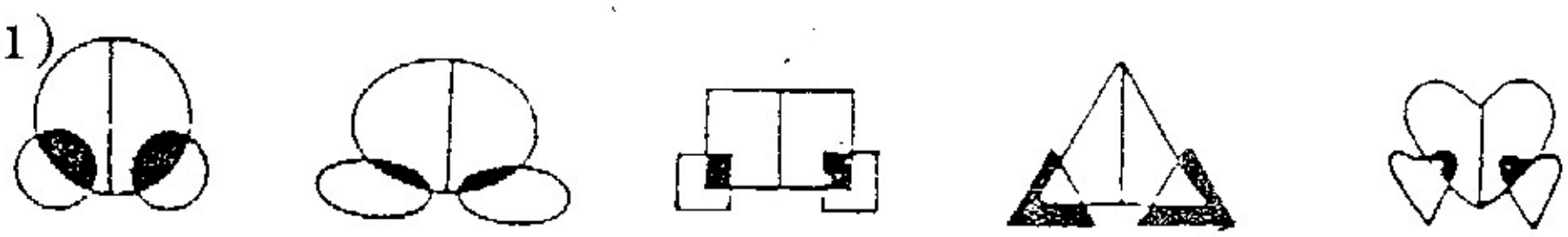

ก ข ค ง จ

(22)

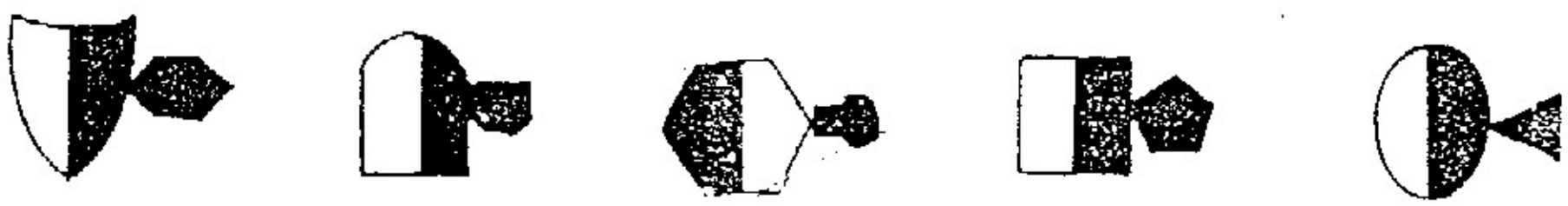

ก ข ง จ

(23)

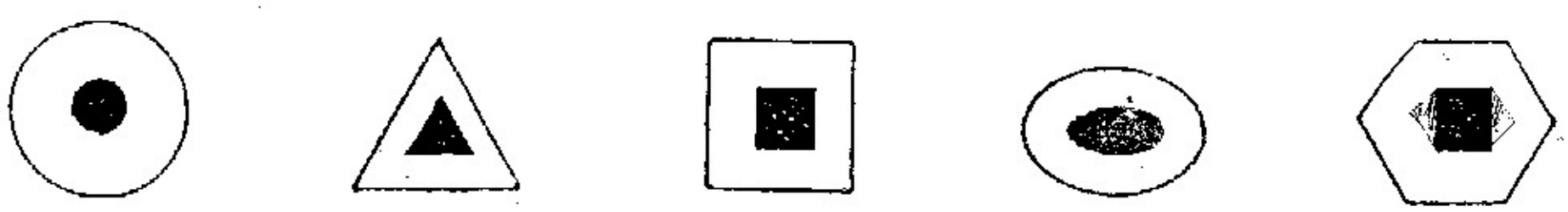

ก ข ค ง จ

(24)

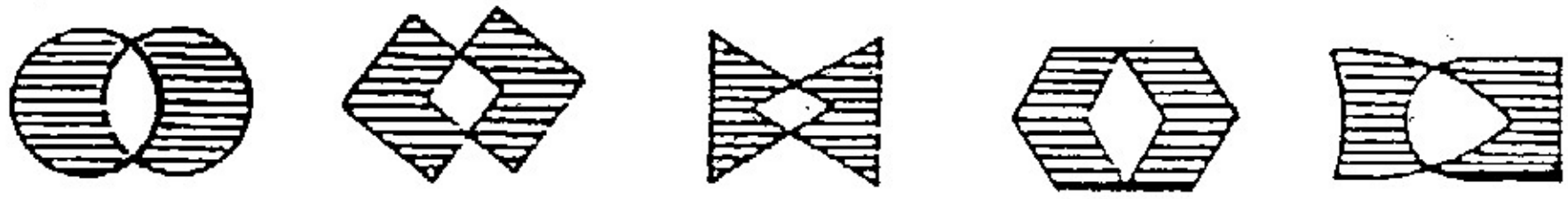

ก ข ค ง จ

(25)

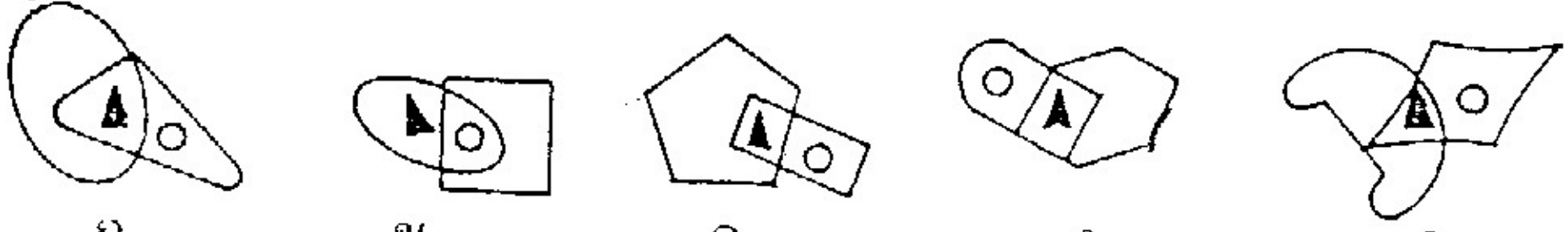

ก ข ค ง จ

(26)

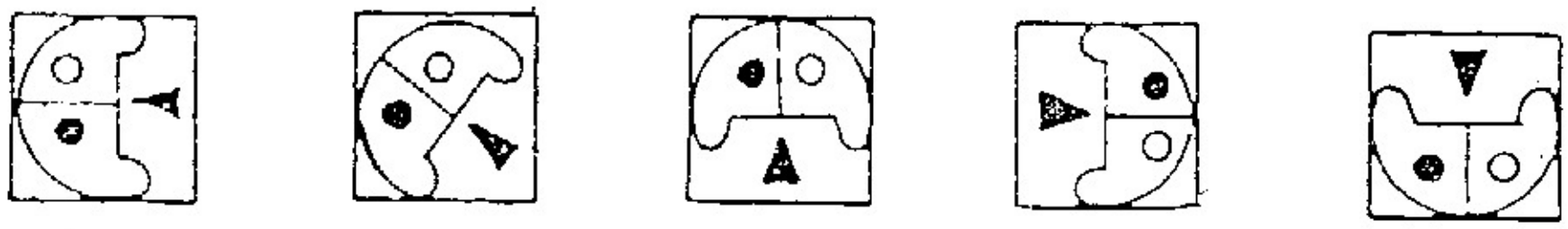

ก ข ค ง จ

(27)

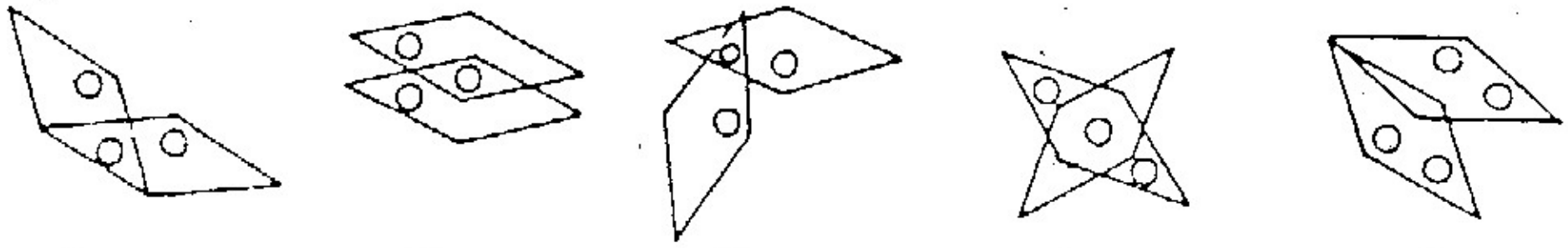

ก ข ค ง จ

(28)

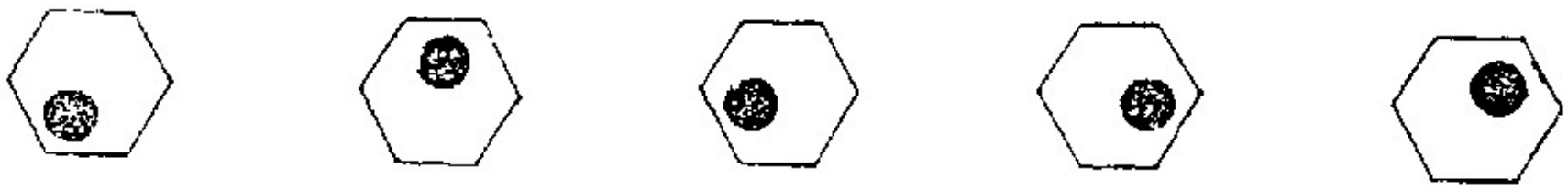

ก ข ค ง จ

(29)

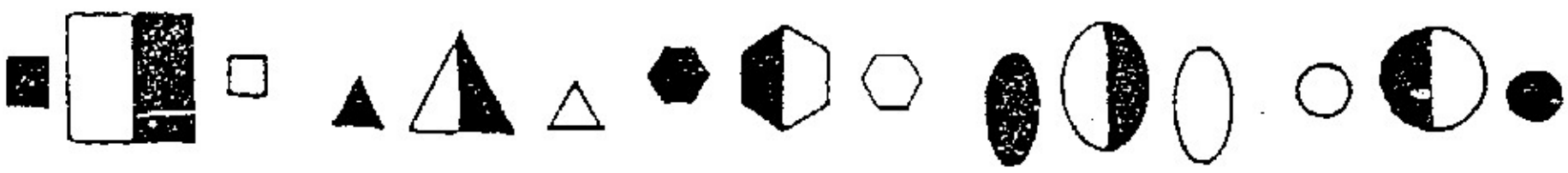

ก ข ค ง จ

(30)

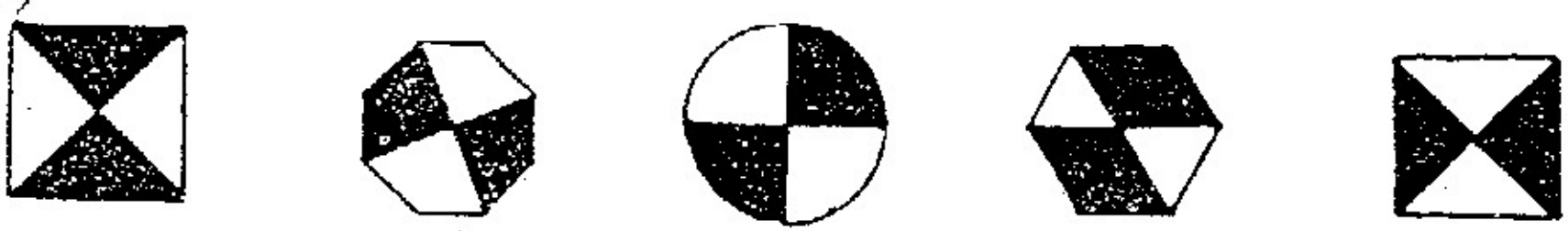

ก ข ค ง จ

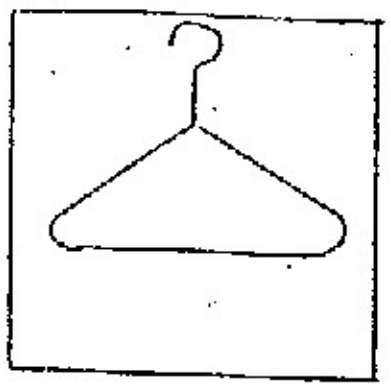

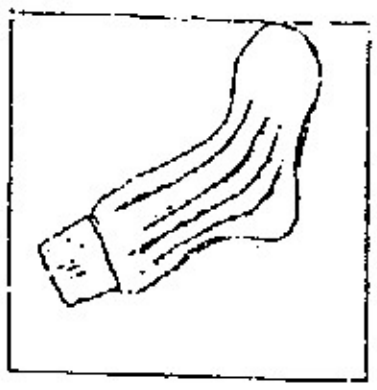

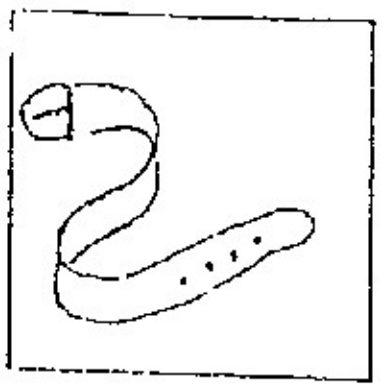

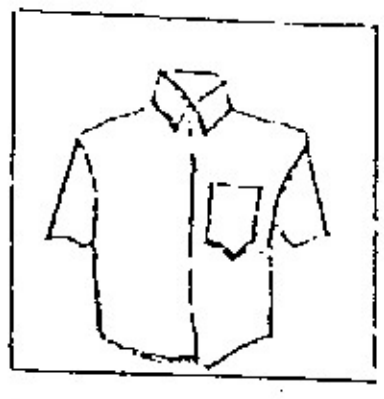

1 2 3

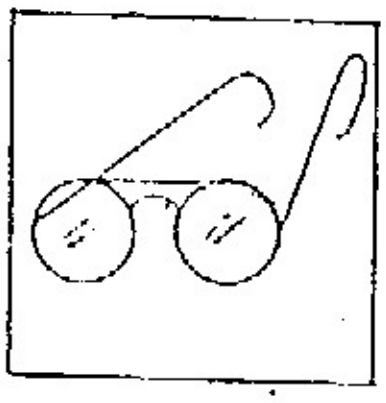

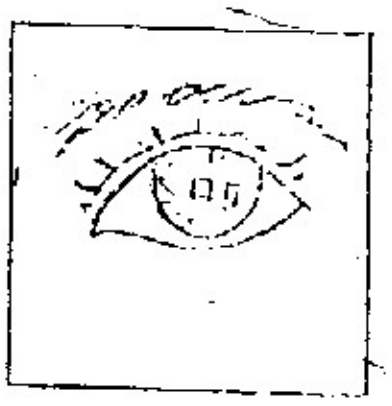

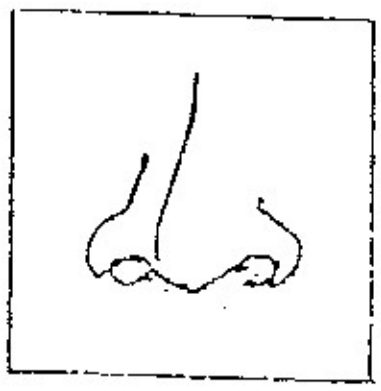

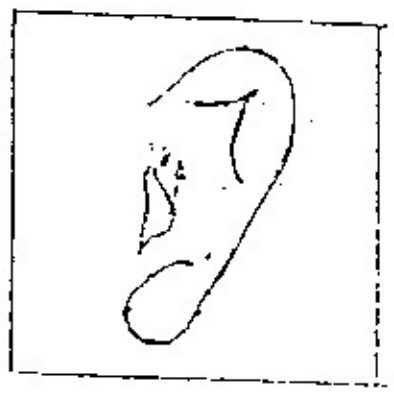

1 2 3

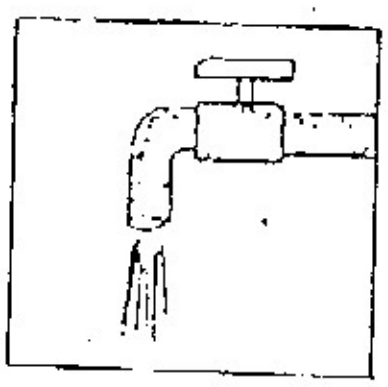

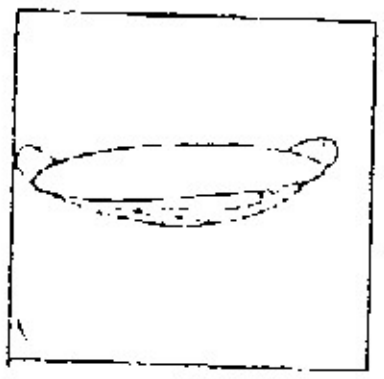

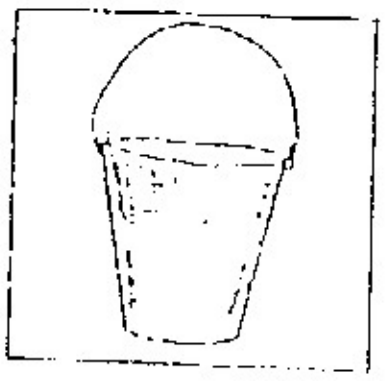

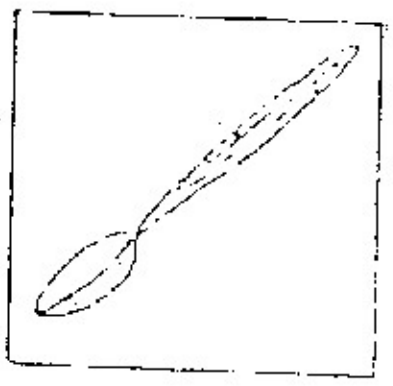

1 2 3

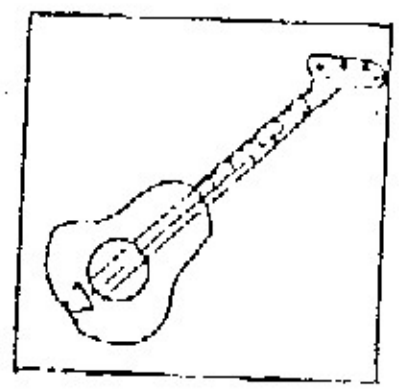

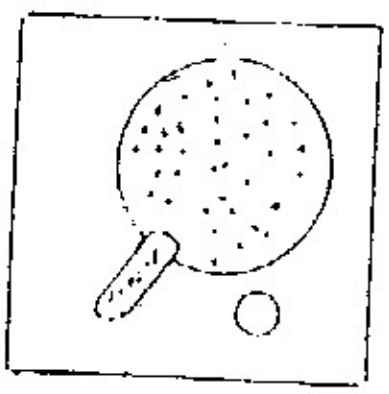

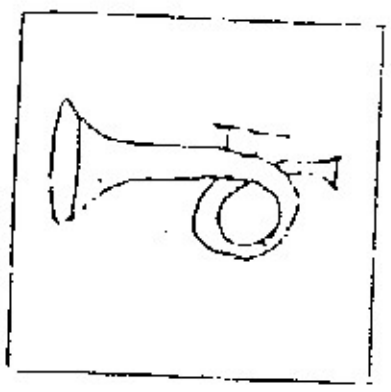

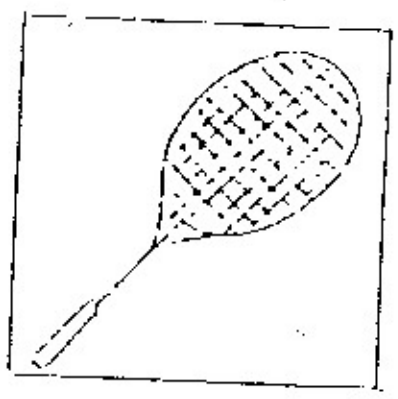

1 2 3

เรียงลำดับเหตุการณ์ก่อน-หลัง

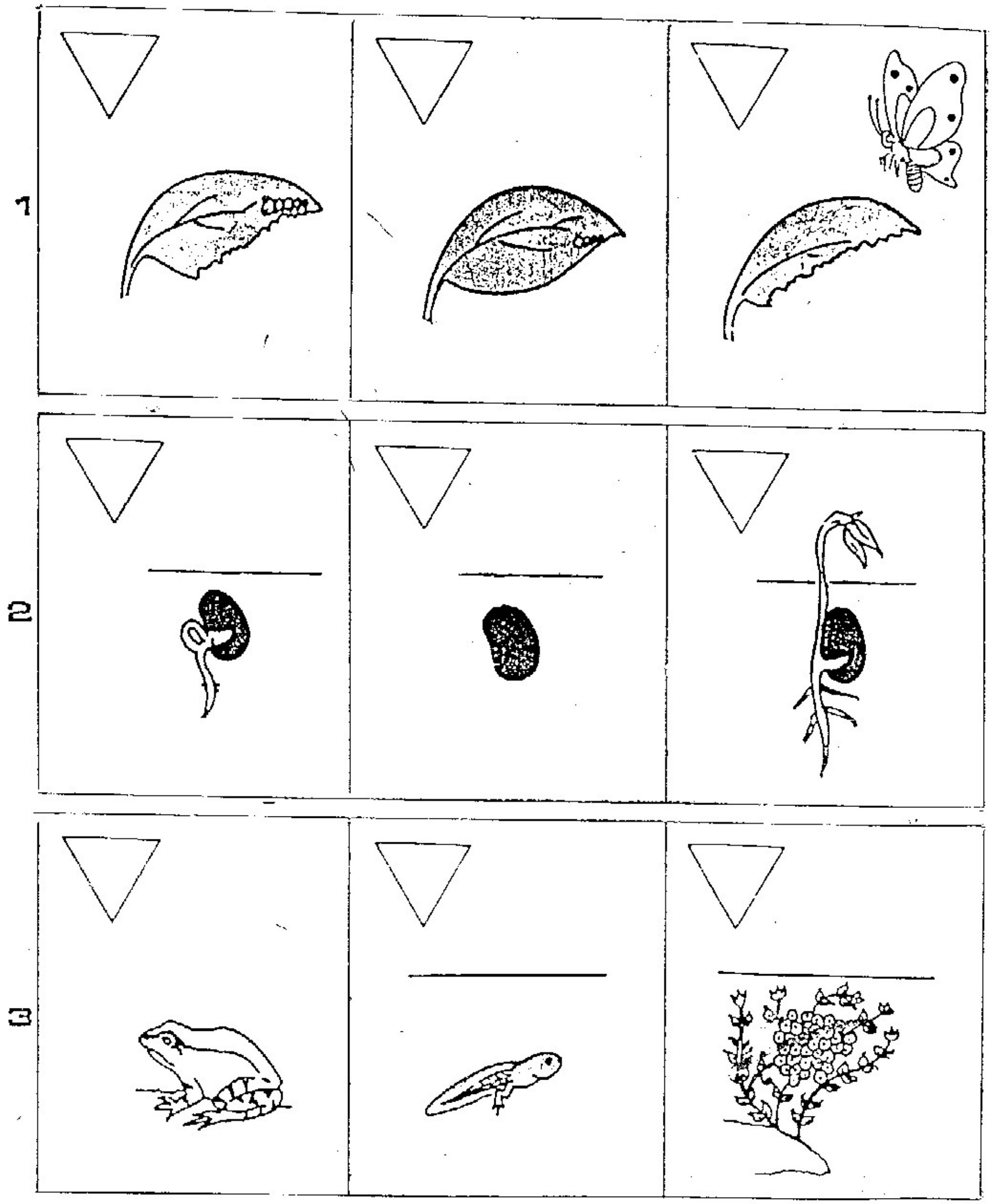

โดยเติมตัวเลข 1-2-3 ลงในช่องว่าง

เรียงลำดับเหตุการณ์ 1, 2, 3

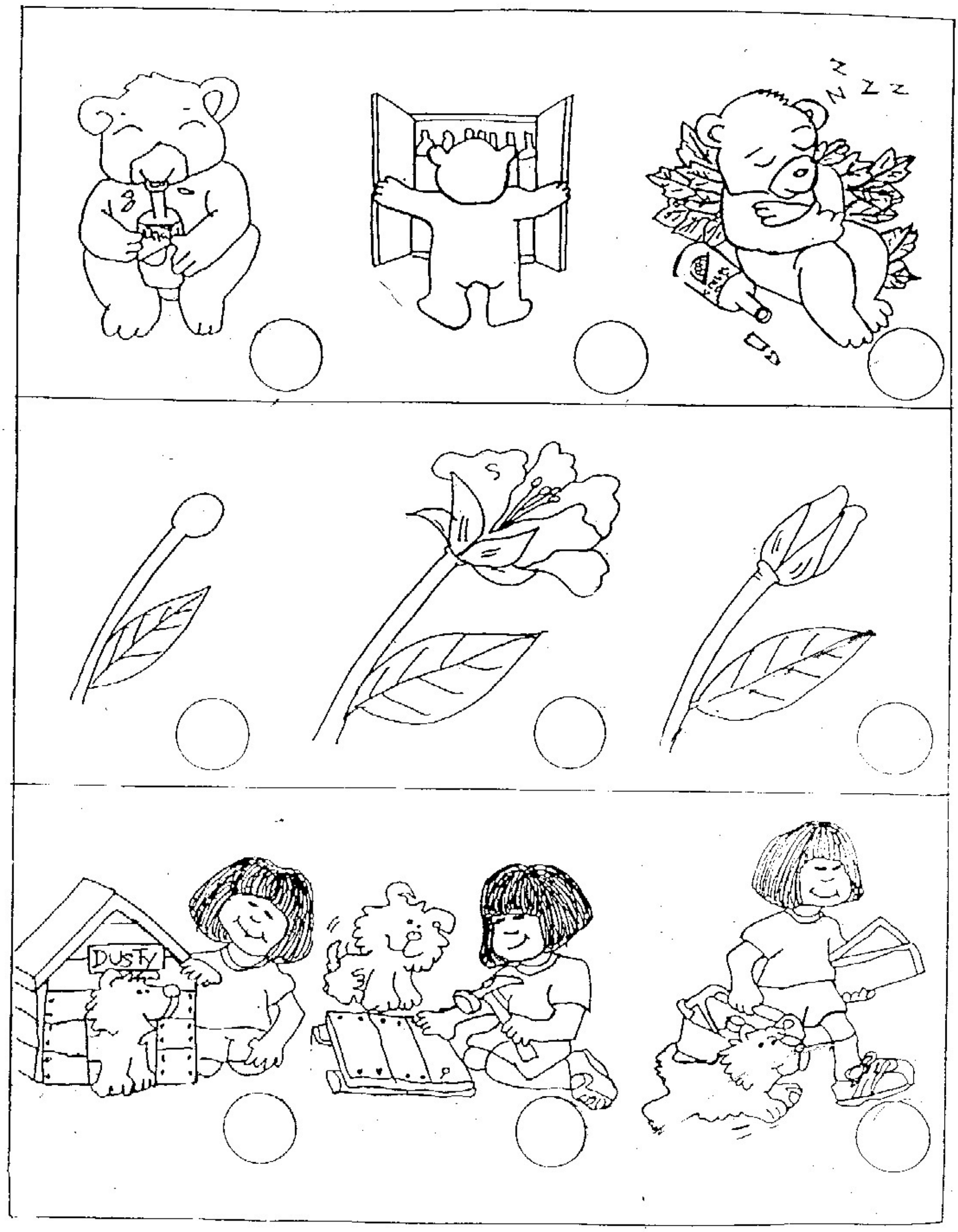

เรียงลำดับเหตุการณ์ 1 - 5

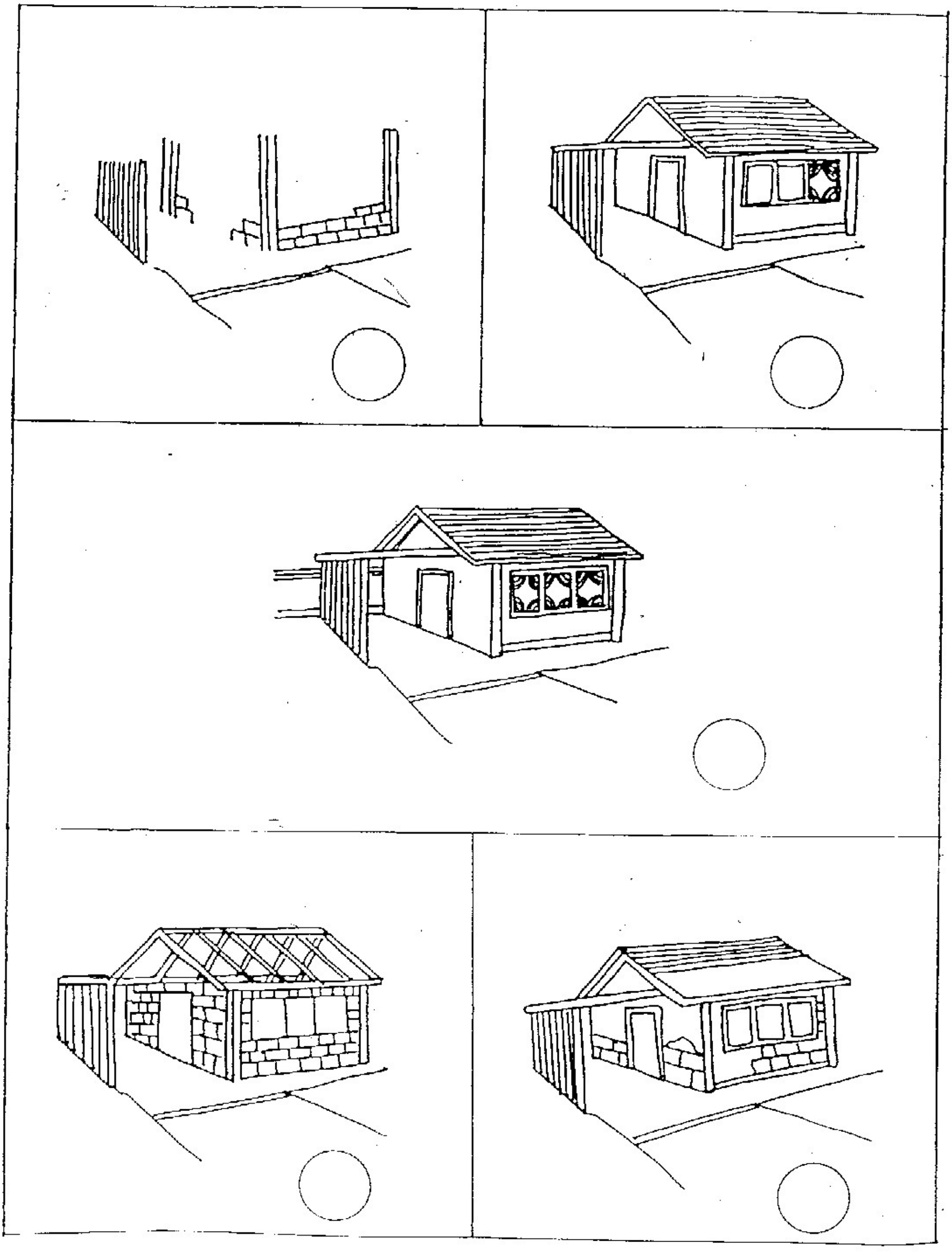